PingoPlus

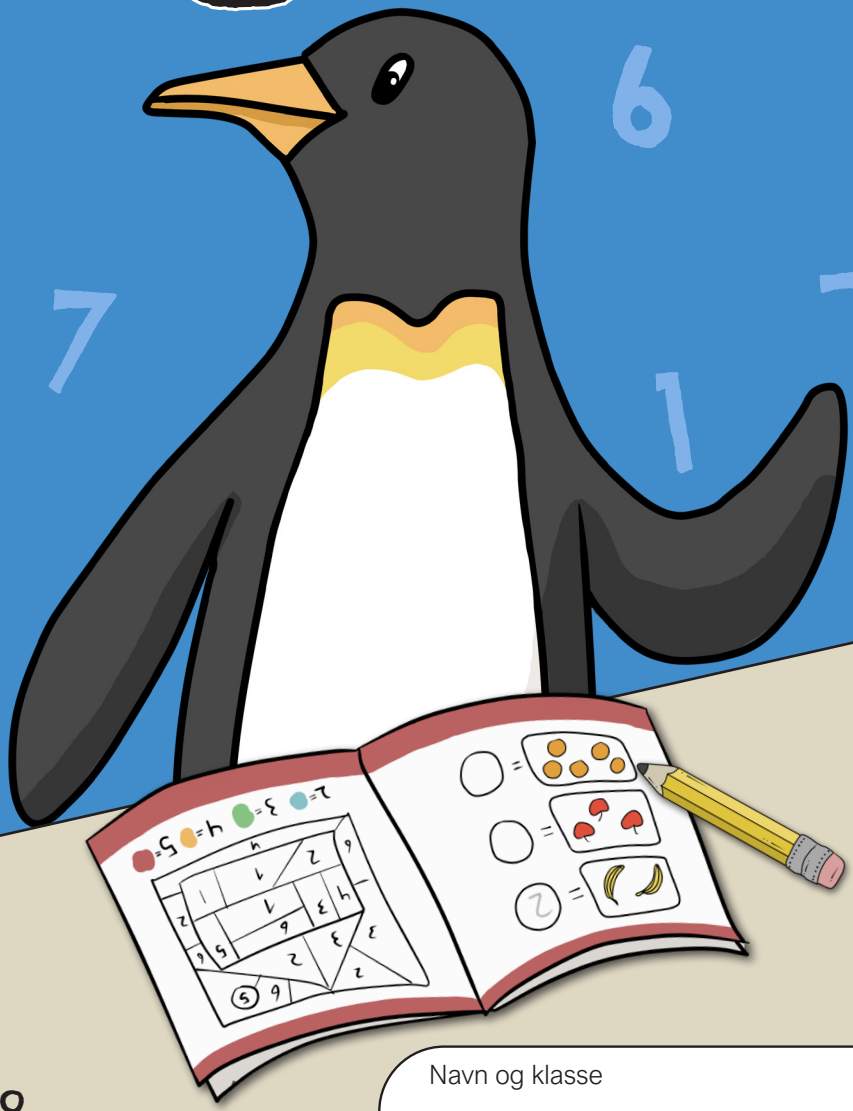

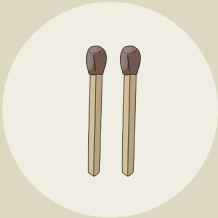

Navn og klasse

Forlaget Pingo

Desiree Nørkjær Jespersen

PingoPlus 2

Lavet af Desiree Nørkjær Jespersen
Illustrationer: Mette Sandlykke og Kathrine Holtum Ingemann
1. udgave, 1.oplag,
Trykt i Danmark

© Forlaget Pingo
2024

ISBN: 978-87-94575-07-2

Denne bog er beskyttet i medfør af gældende dansk lov om ophavsret. Kopiering må kun ske i overensstemmelse med loven. Det betyder f.eks. at kopiering til undervisningsbrug kun må ske efter aftale med Copydan Tekst og Node.

SVANEMÆRKET

PingoPlus

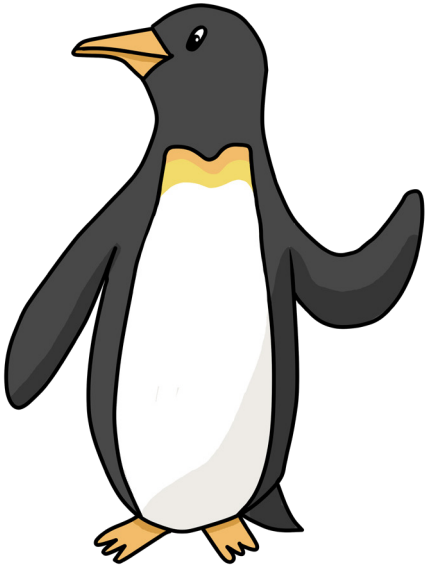

Forlaget Pingo
af Desiree Nørkjær Jespersen

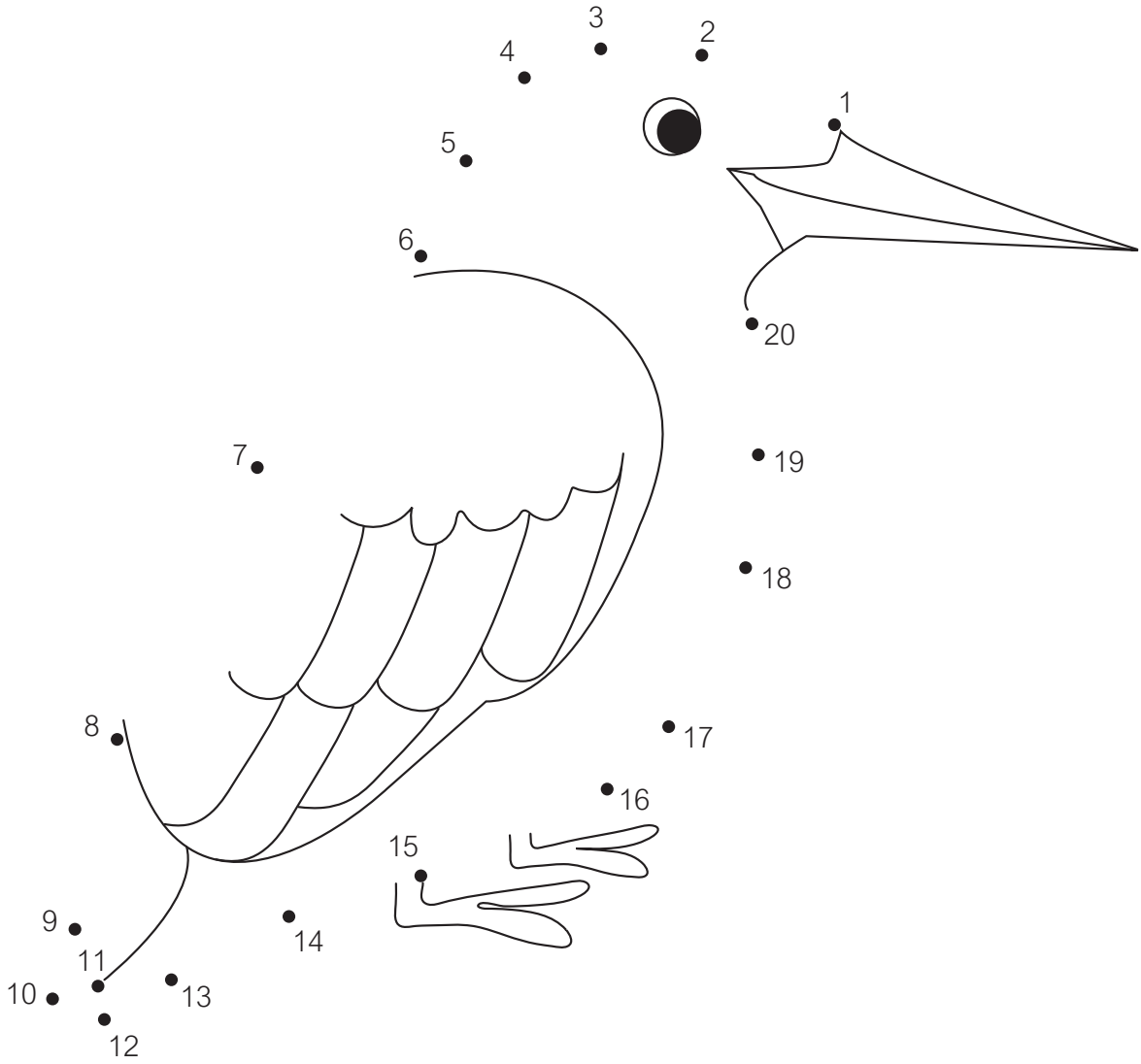

Tegn streg fra prik til prik. Start ved 1 og fortsæt i tallenes rækkefølge.

Farvelæg tegningen.

PingoPlus
Forlaget Pingo

Sæt streg mellem tallene. Start ved 10, 11 og tæl helt frem til 20.

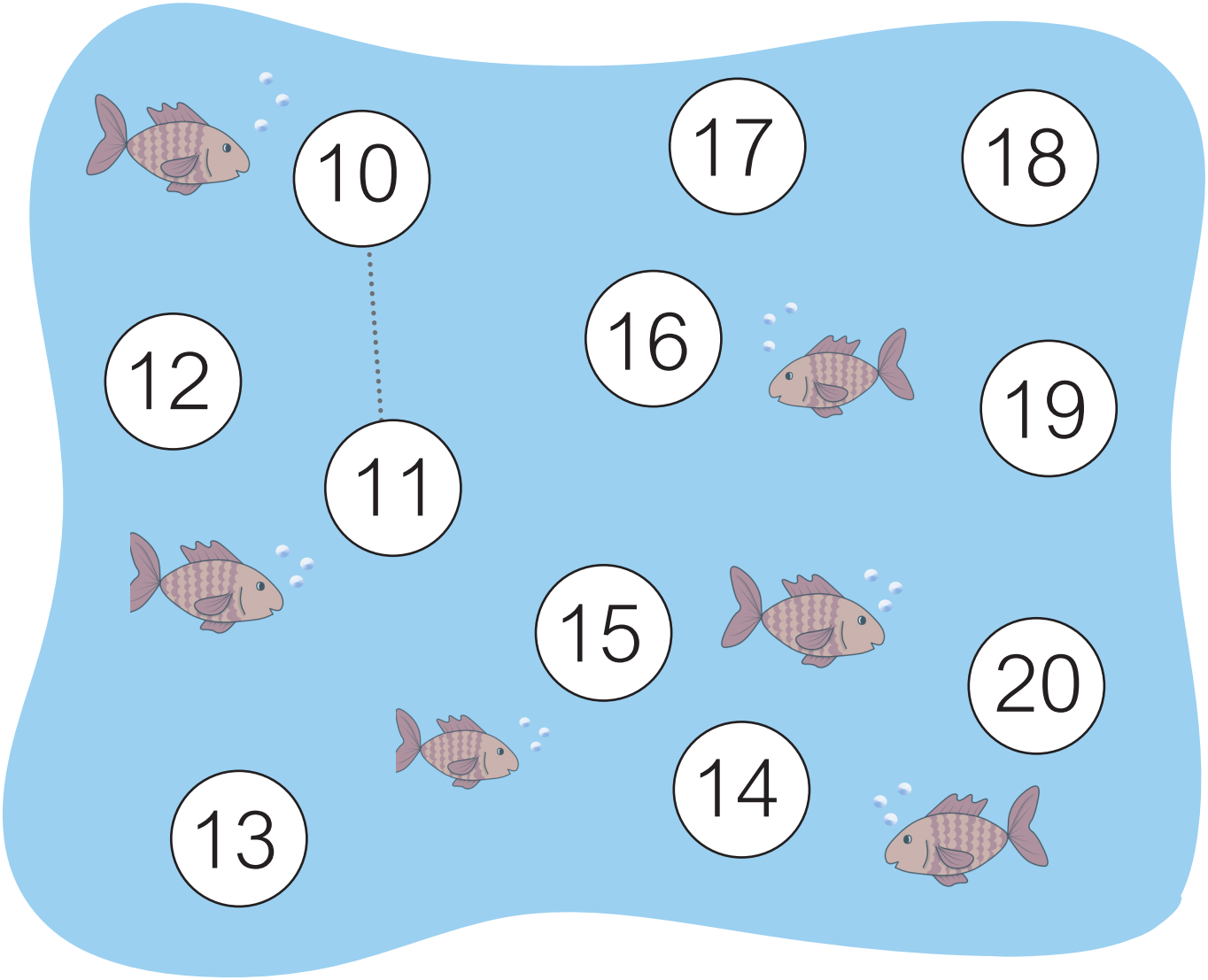

Skriv de tal, der mangler.

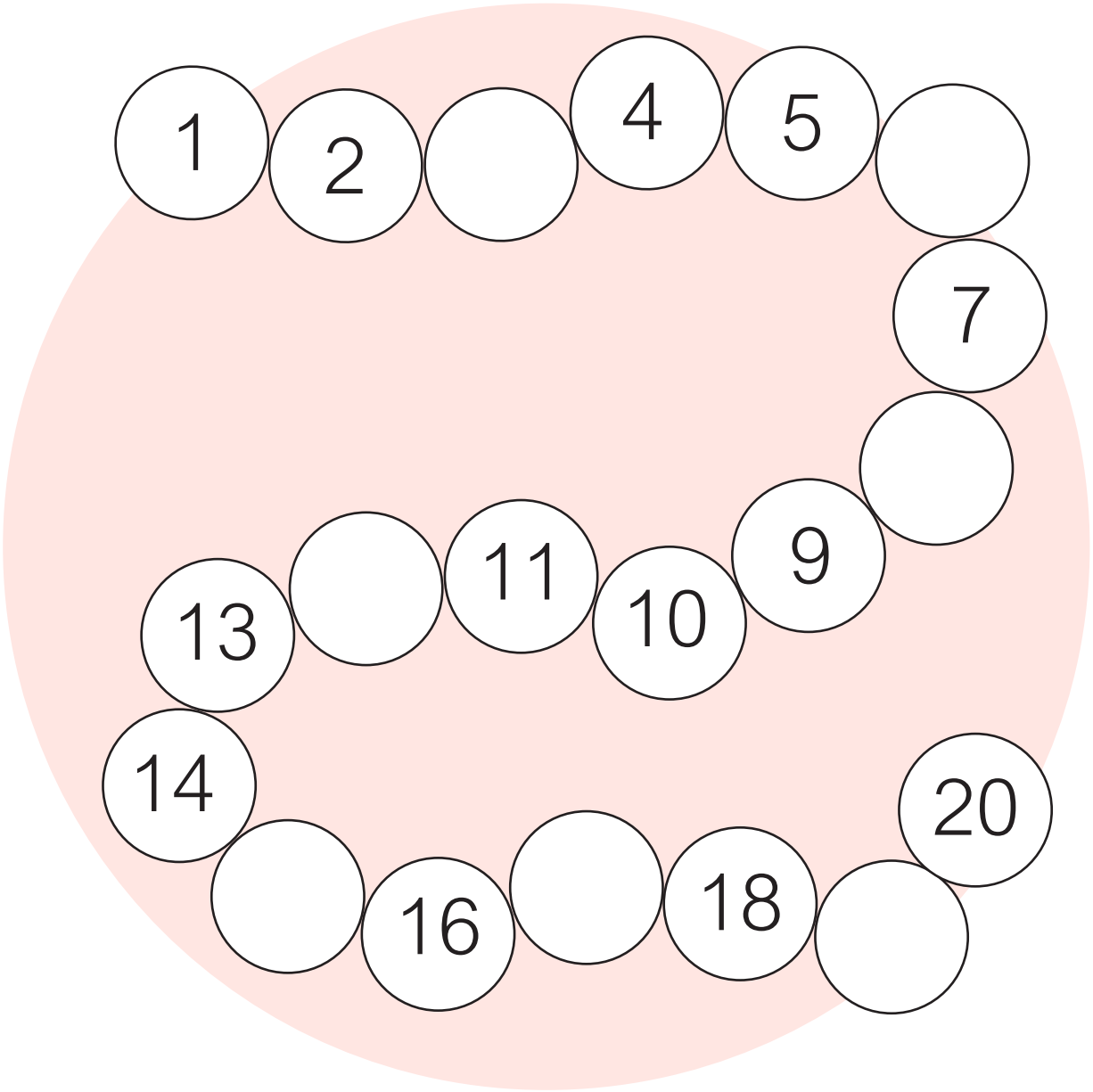

PingoPlus
Forlaget Pingo

Tæl og sæt streg.

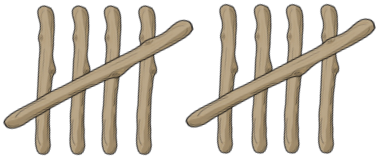

10

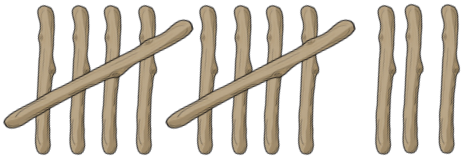

11

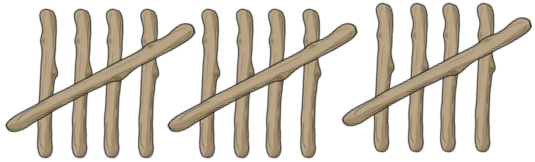

13

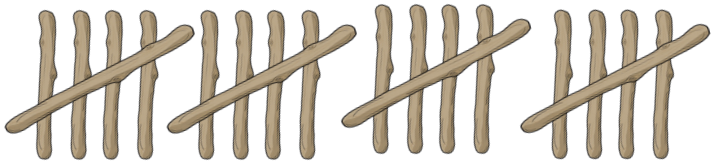

15

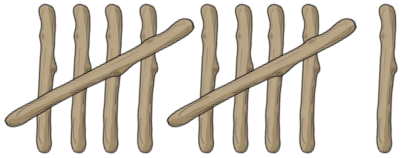

17

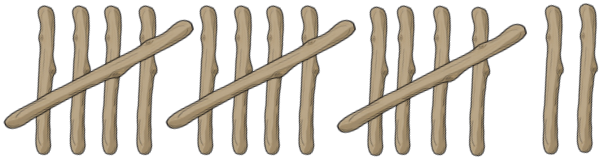

20

Farv det rigtige antal.

8

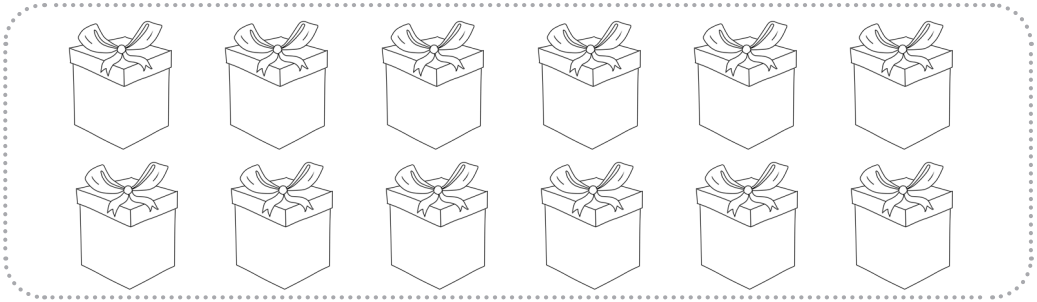

10

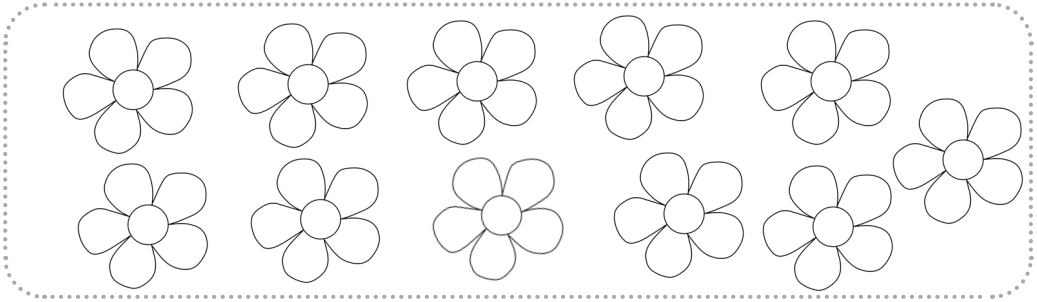

12

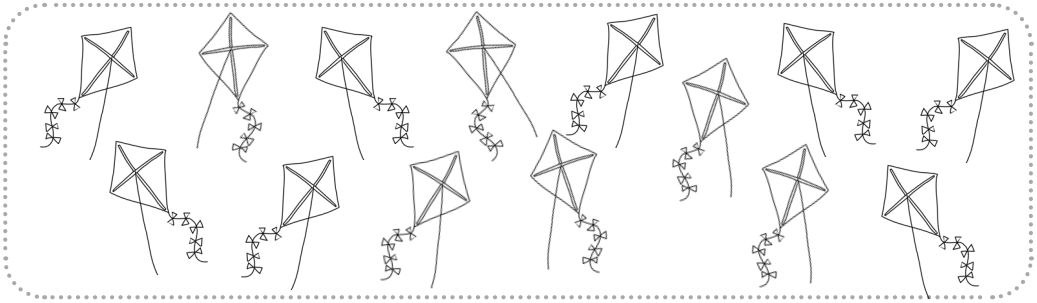

14

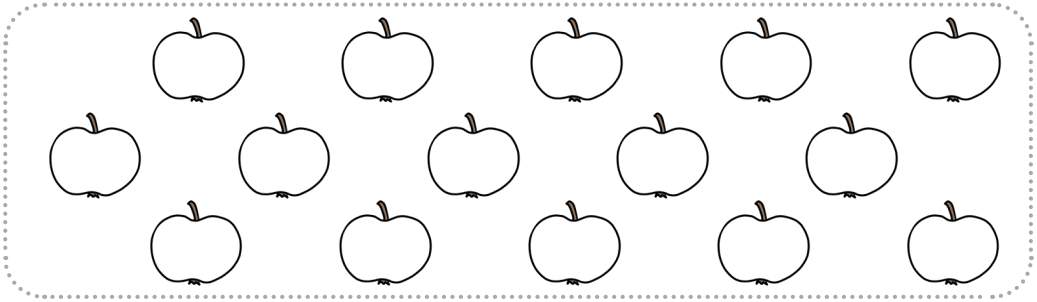

PingoPlus
Forlaget Pingo

Tæl og skriv. Hvad er der flest af?

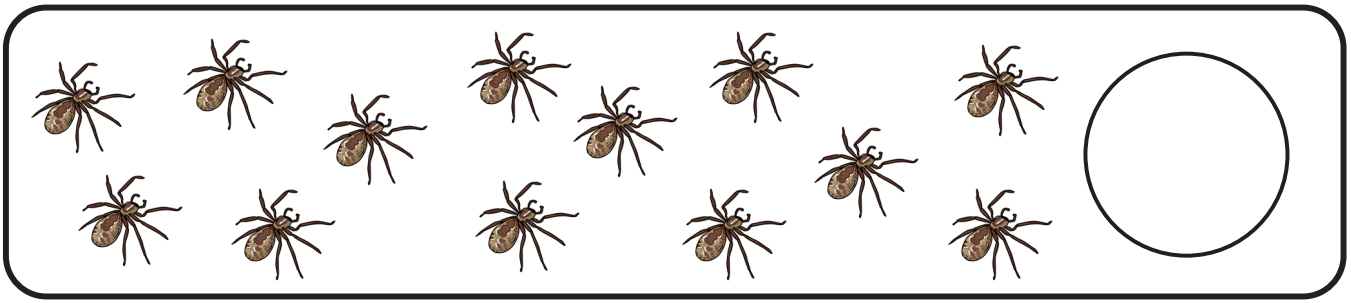

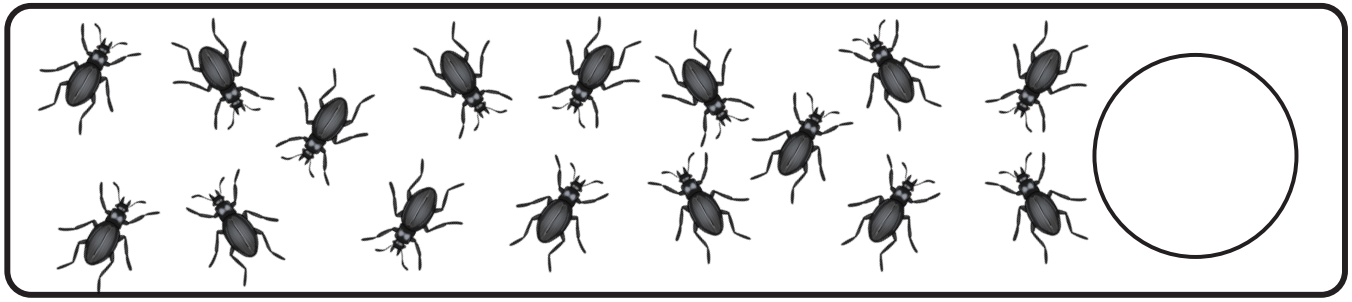

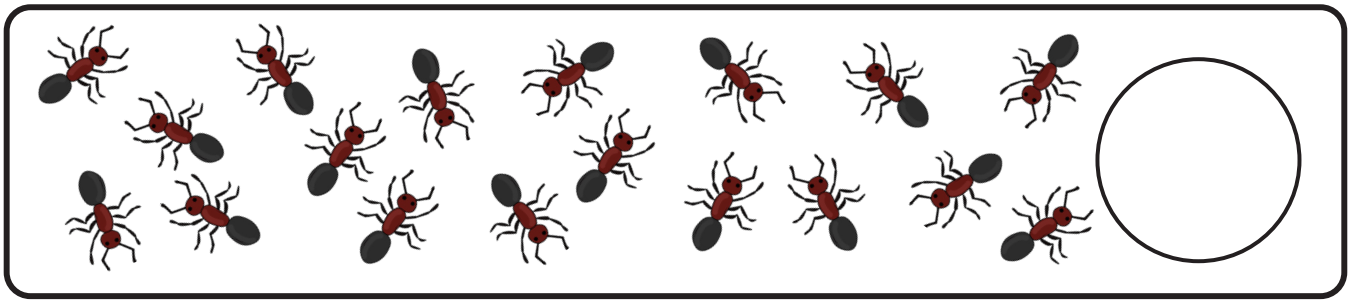

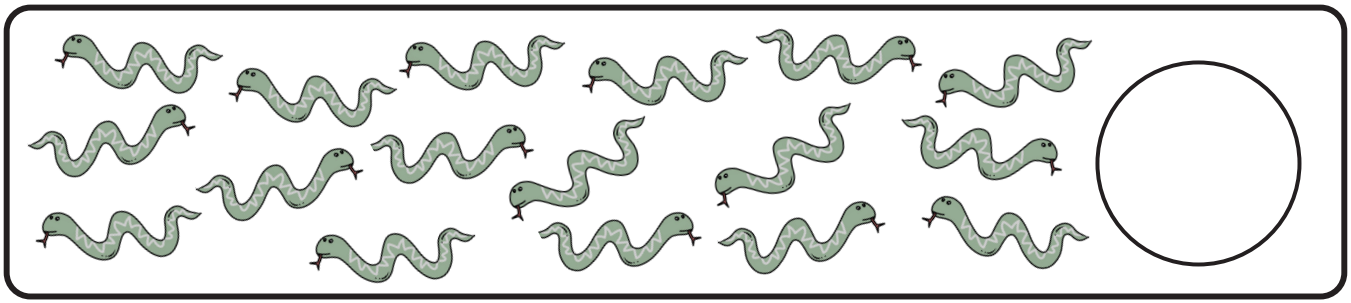

Tæl og sæt streg.

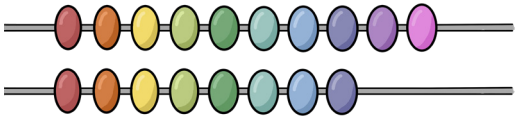

2

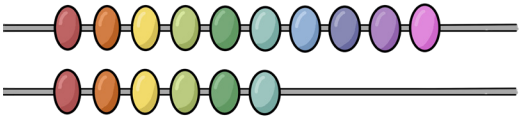

4

6

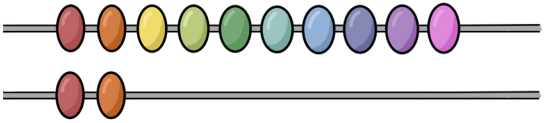

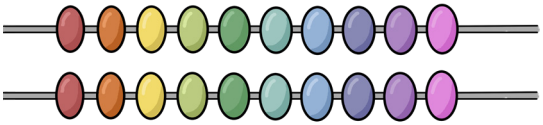

8

10

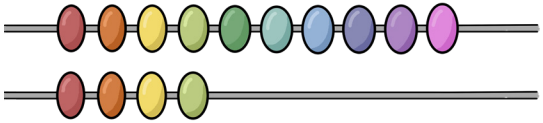

12

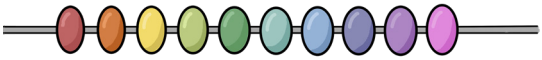

14

16

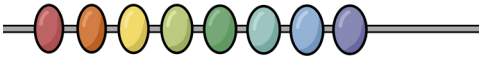

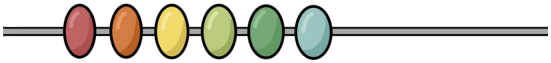

18

20

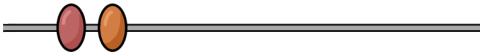

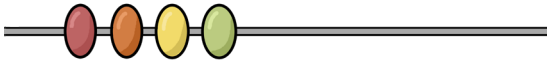

PingoPlus
Forlaget Pingo

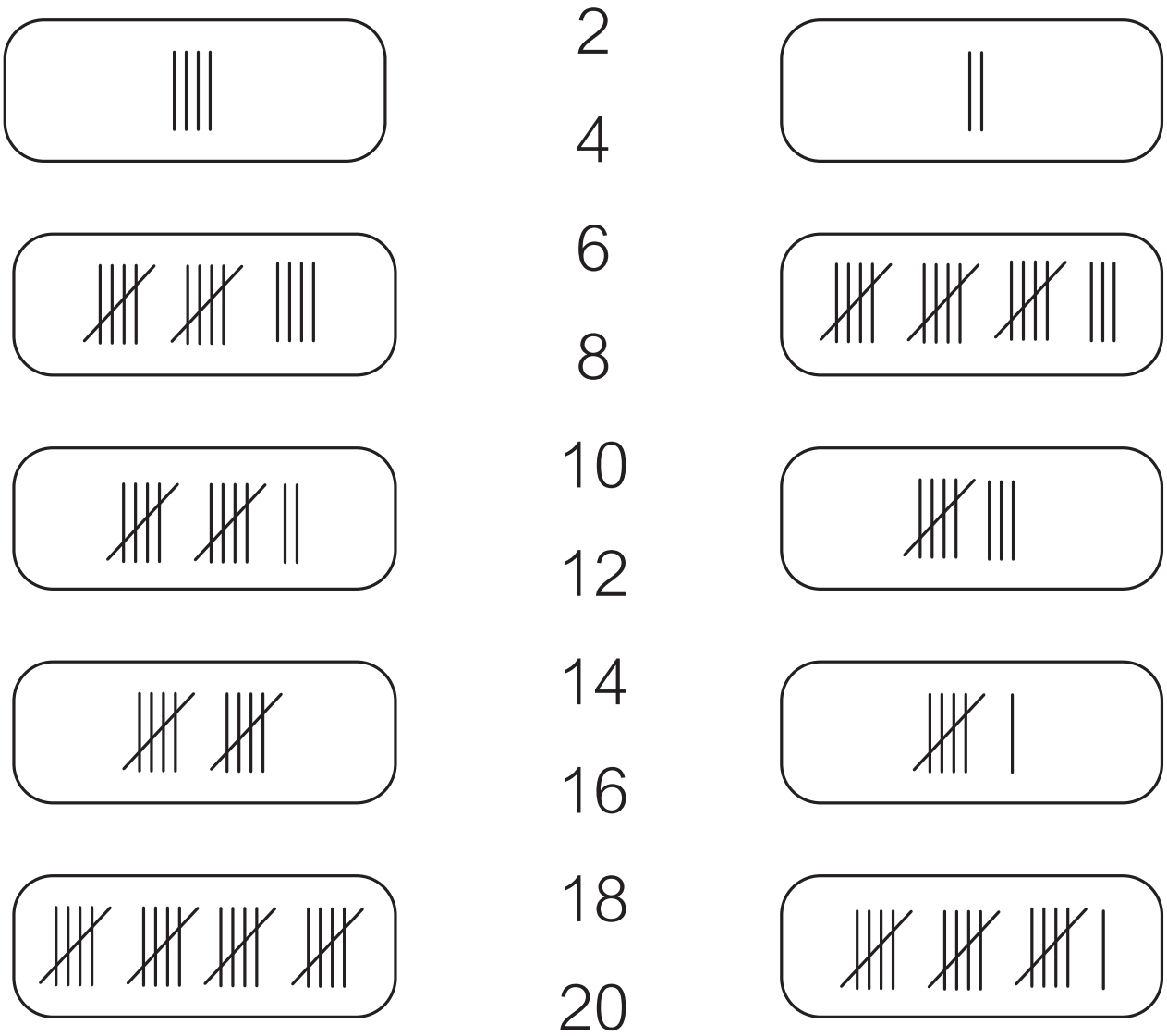

Tæl og sæt streg.

Regn og sæt streg.

7 + 4	13	9 + 4
12 + 2	16	8 + 6
10 + 3	10	9 + 2
8 + 4	11	9 + 7
9 + 1	18	9 + 9
11 + 5	12	6 + 4
6 + 12	14	6 + 6

PingoPlus
Forlaget Pingo

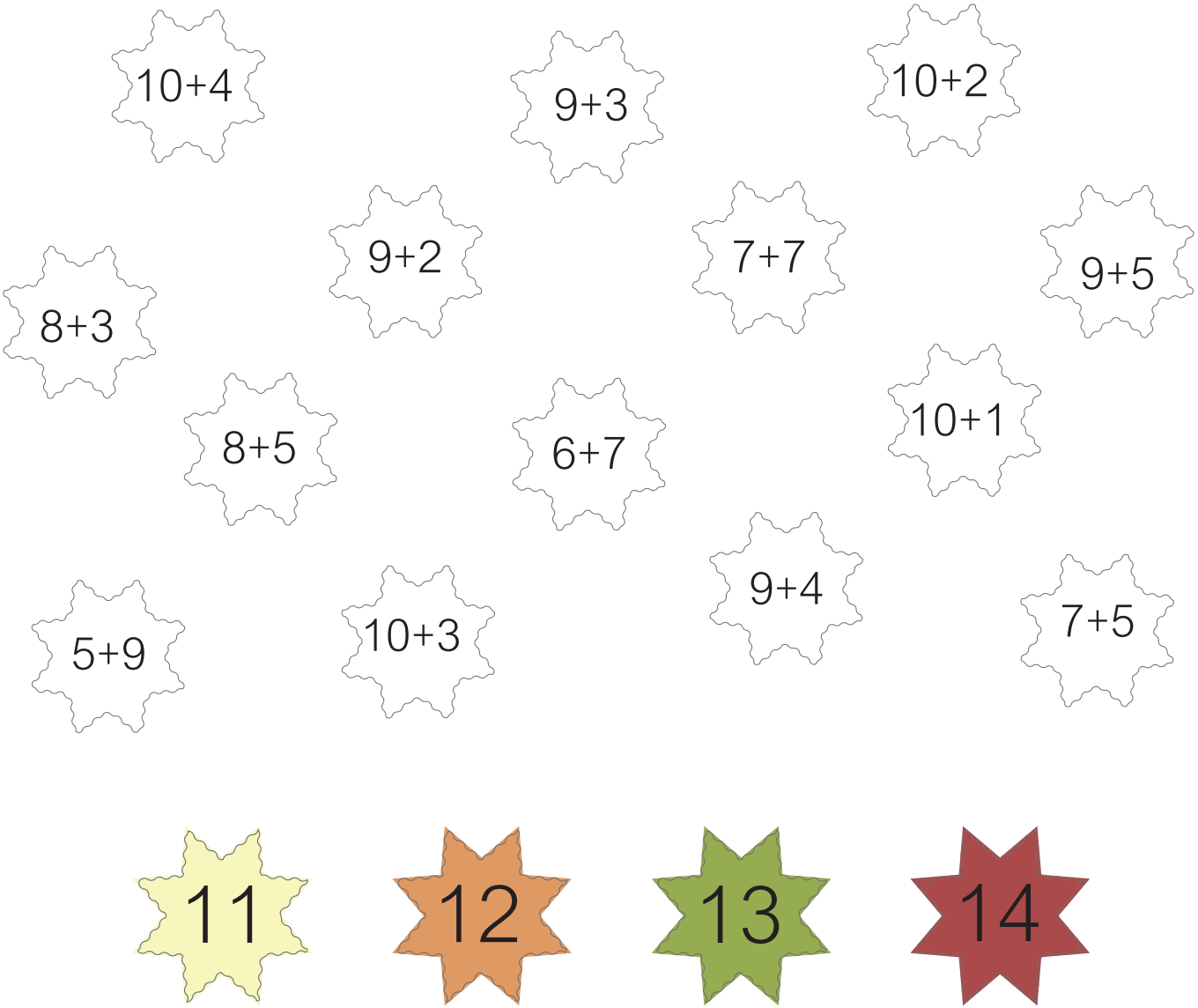

Regn og farv stjernerne i de rigtige farver.

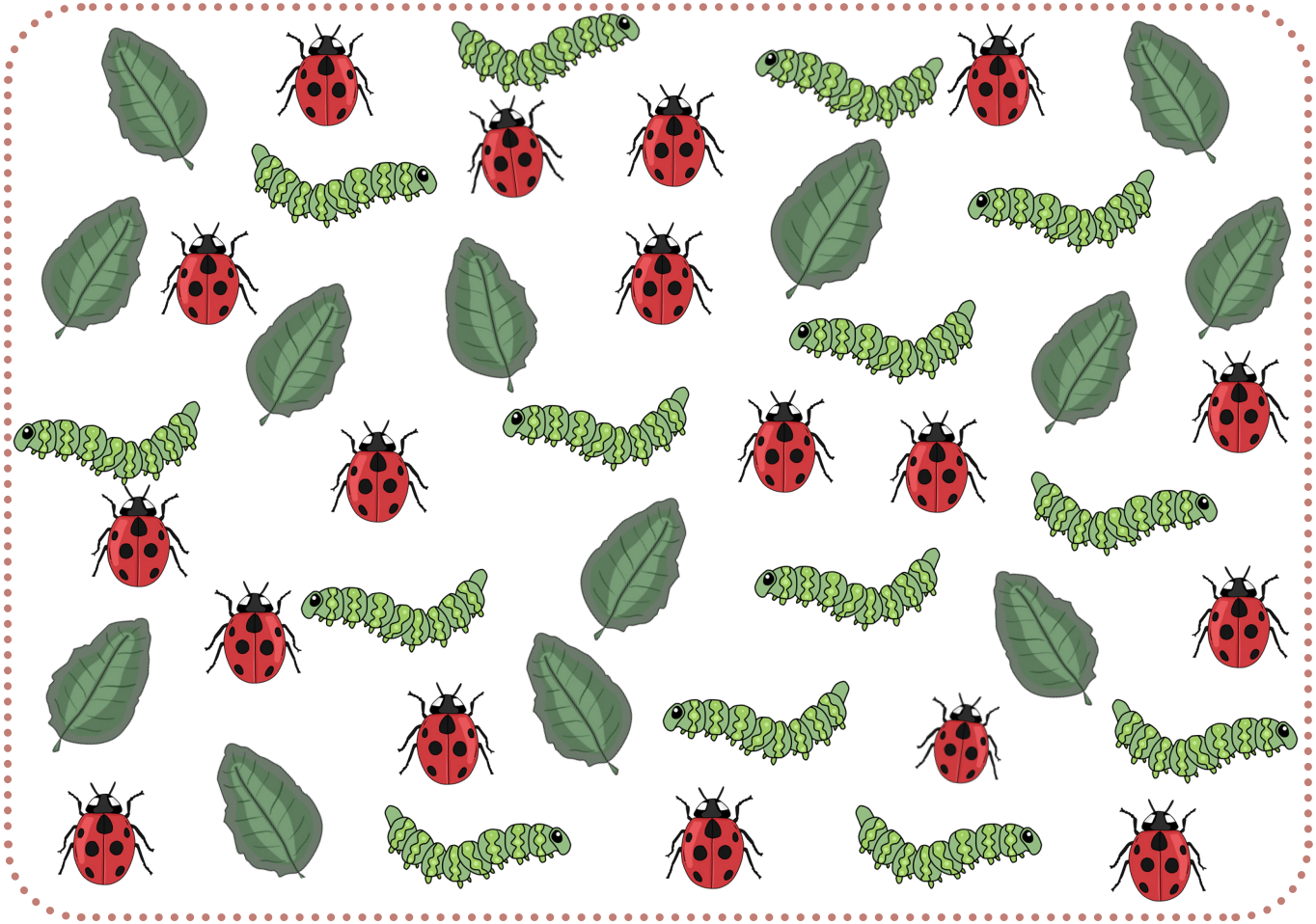

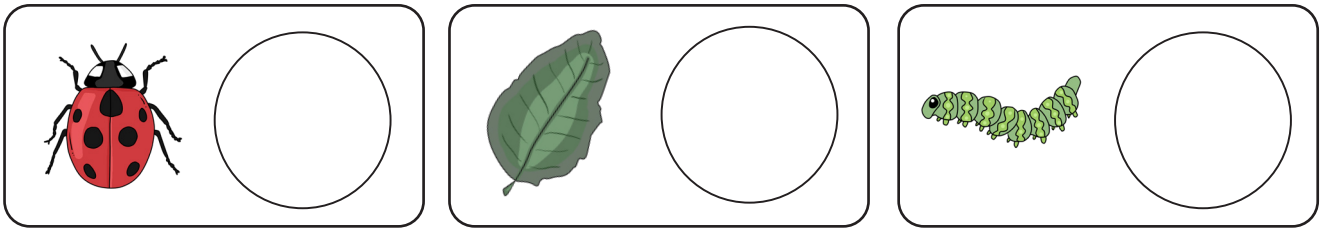

Tæl og skriv. Hvad er der flest af?

PingoPlus
Forlaget Pingo

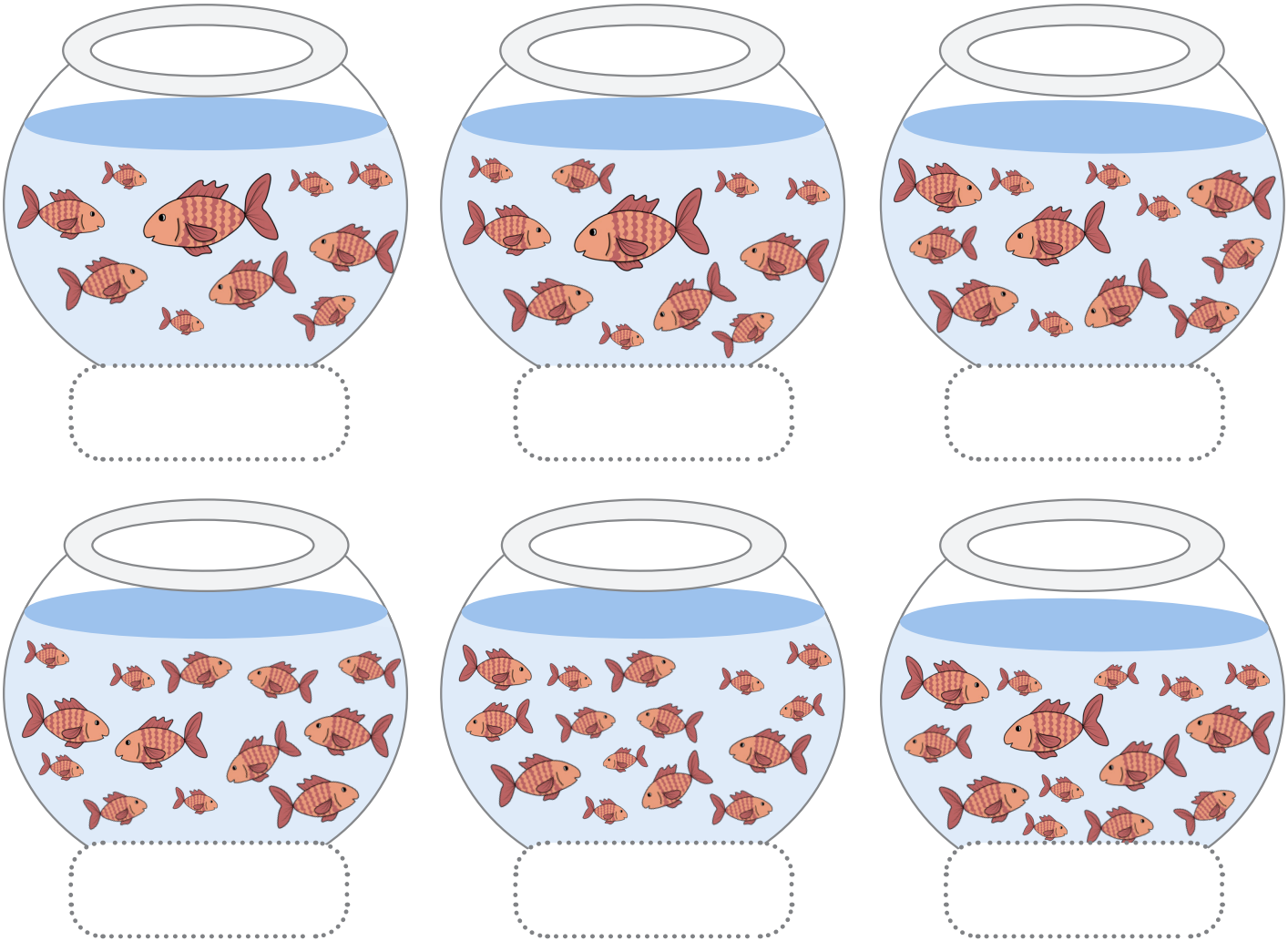

Tæl og skriv. Hvor er der flest fisk?

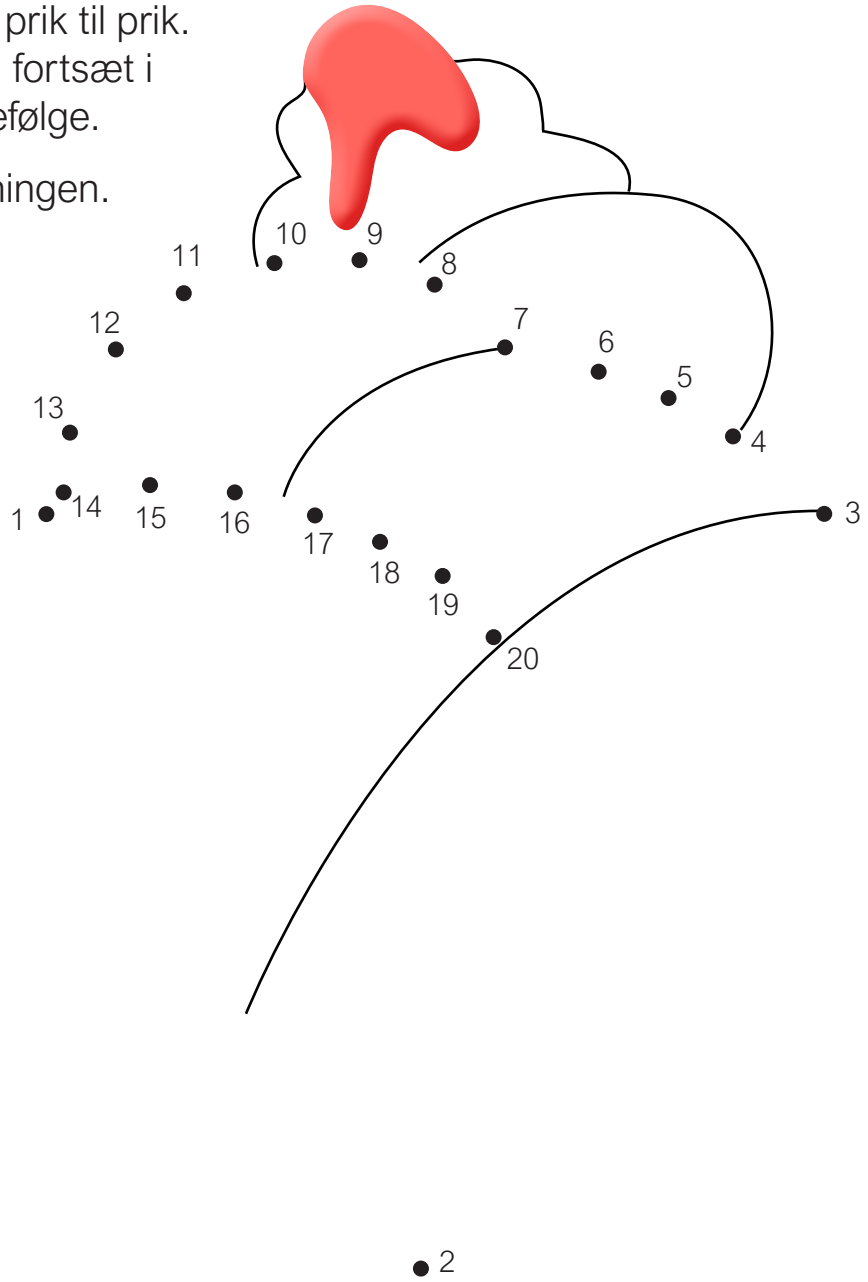

Tegn streg fra prik til prik.
Start ved 1 og fortsæt i tallenes rækkefølge.

Farvelæg tegningen.

PingoPlus
Forlaget Pingo

Skriv tallene før og efter.

11	12			
		12	13	14
		15		
	16			
			19	

Regn og skriv.

10 + 5 =

11 + 5 =

12 + 3 =

13 + 7 =

14 + 1 =

8 + 10 =

18 + 1 =

15 + 5 =

16 + 2 =

11 + 5 =

18 + 2 =

9 + 8 =

7 + 11 =

17 + 2 =

PingoPlus
Forlaget Pingo

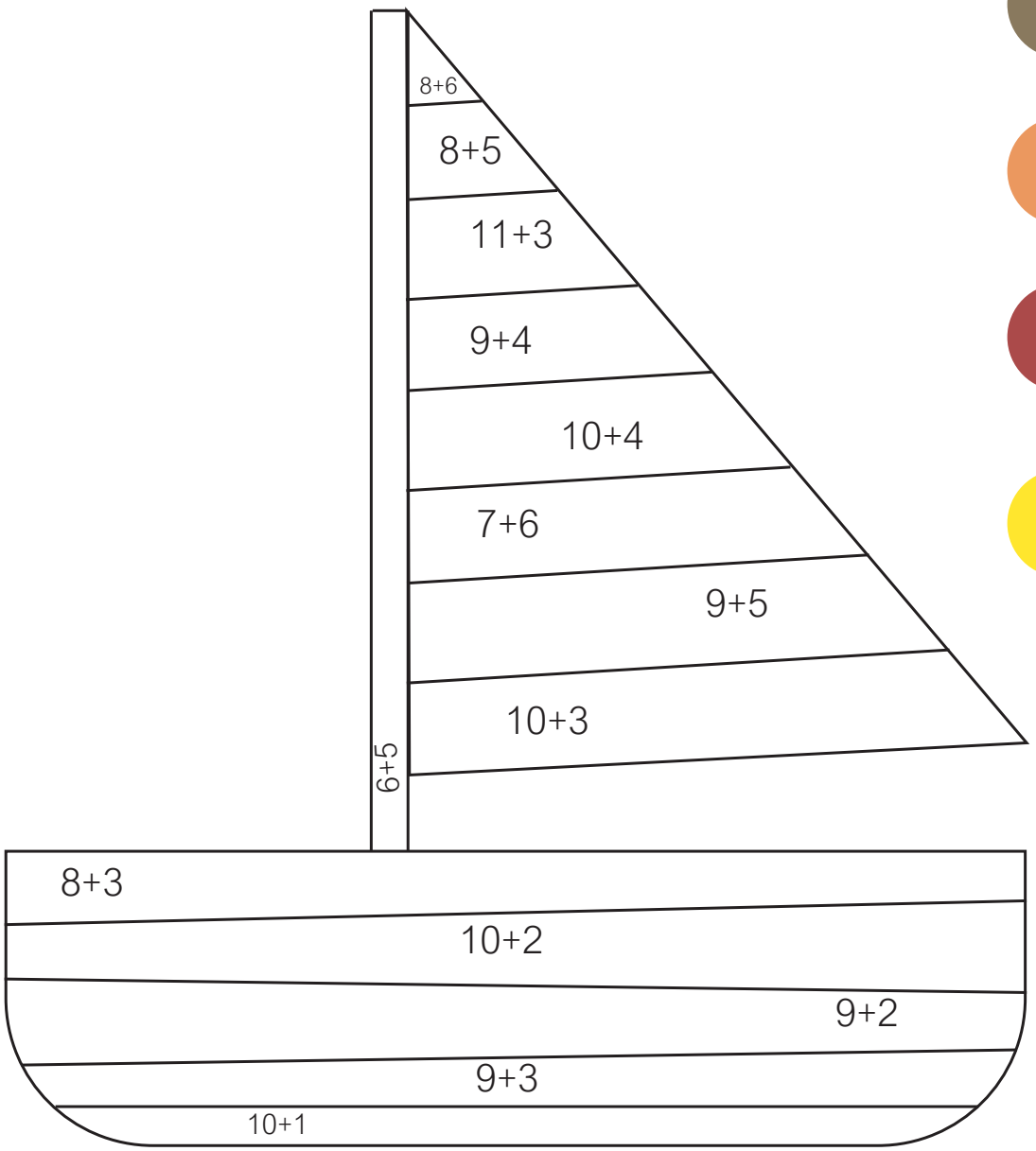

Regn og farv billedet i de rigtige farver.

11

12

13

14

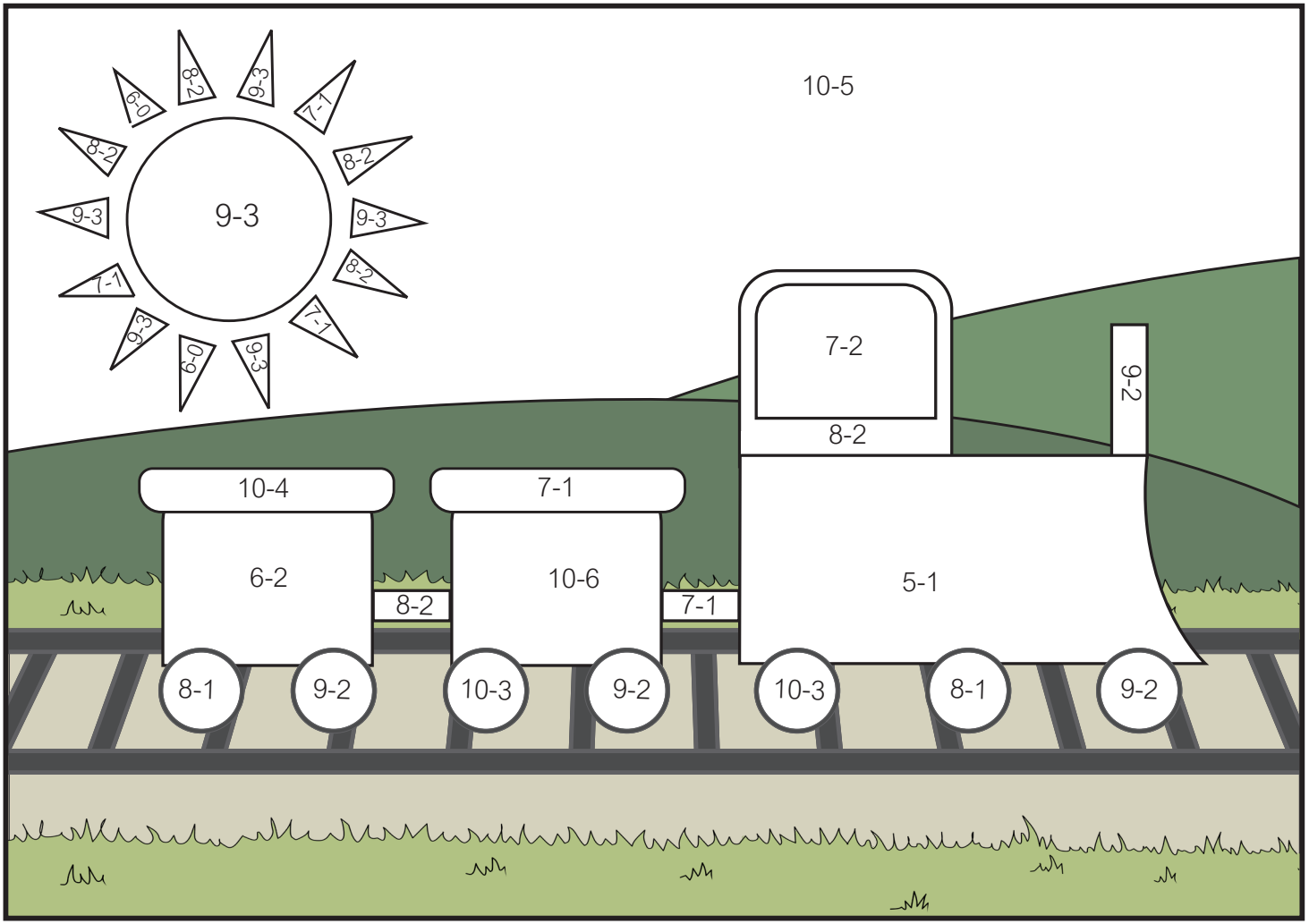

Regn og farv billedet i de rigtige farver.

4 5 6 7

PingoPlus
Forlaget Pingo

Regn og skriv.

13 - 1 =	20 - 5 =
15 - 3 =	19 - 3 =
17 -2 =	18 - 4 =
18 - 5 =	17 - 7 =
14 - 4 =	16 - 4 =
19 - 7 =	15 - 5 =
18 - 8 =	16 - 5 =

Plus tallene. Både lodret og vandret.

SÅDAN GØR DU

8	+	3	=	11
+		+		
5	+	9	=	14
=		=		
13		12		

5	4	
5	7	
		+

7	6	
3	8	
		+

10	5	
7	12	
		+

9	3	
5	9	
		+

PingoPlus
Forlaget Pingo

Minus tallene. Både lodret og vandret.

SÅDAN GØR DU

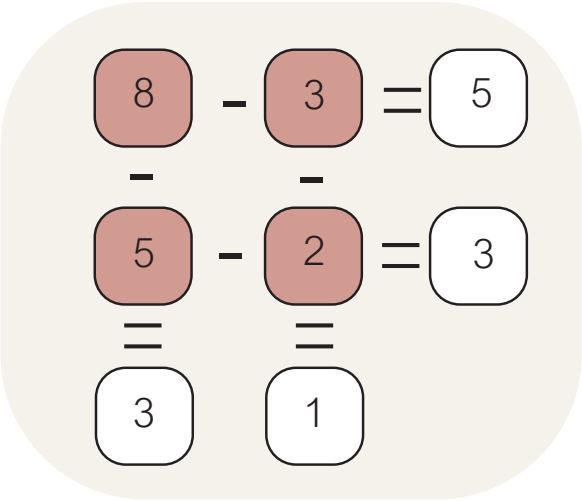

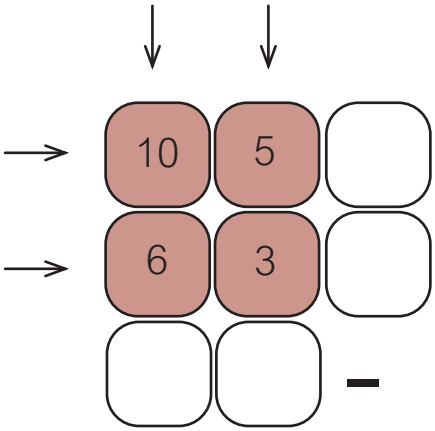

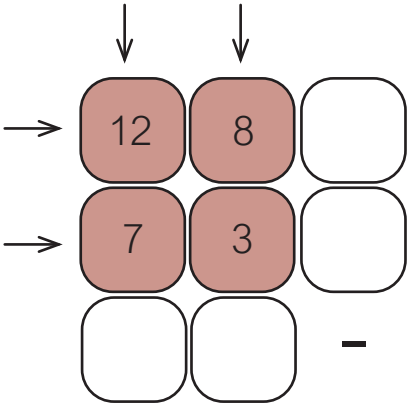

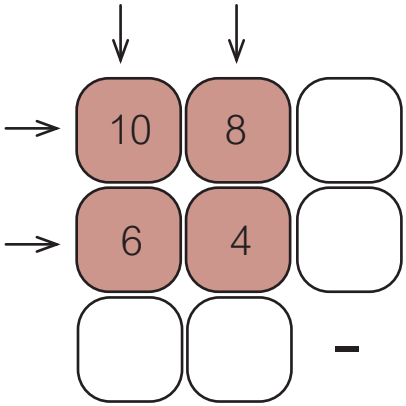

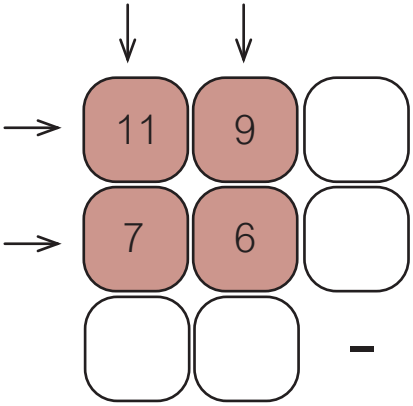

Hvad giver 20? Sæt streg

11+5

16+4 17+3

20+0

18+2

10+12

20

19+1

13+7

16+6

17+5 8+12

9+11

Hvad giver 10? Sæt streg

19-9

15-5 13-5

10-0

18-6

20-10

10

19-8

14-3

9-2

17-7

20-8

13-3

Hvad giver 15?

_____ +_____ = 15
_____ +_____ = 15
_____ +_____ = 15
_____ +_____ = 15

Hvad giver 5?

_____ - _____= 5
_____ - _____= 5
_____ - _____= 5
_____ - _____= 5

PingoPlus
Forlaget Pingo

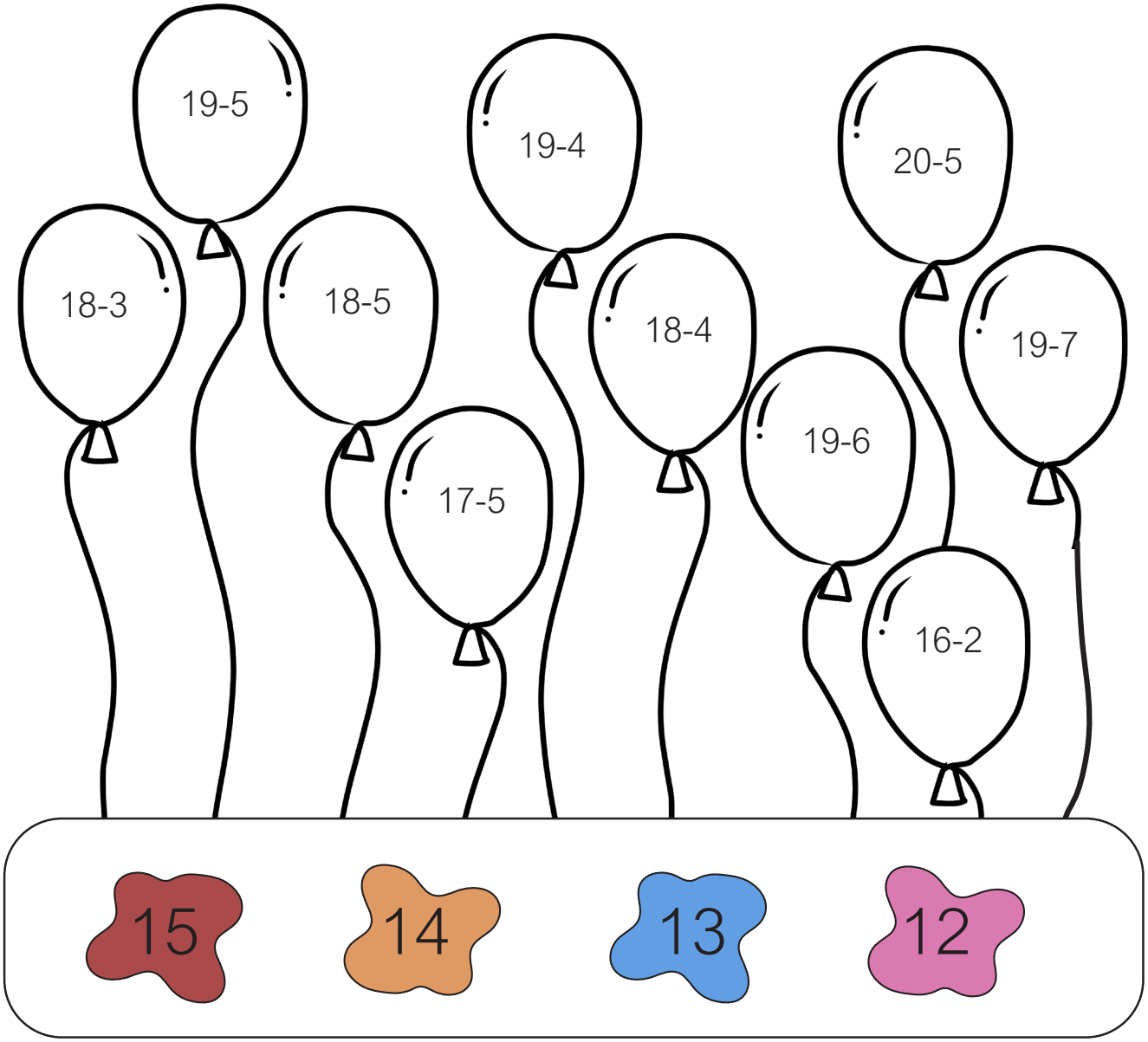

Regn og farv ballonerne i de rigtige farver.

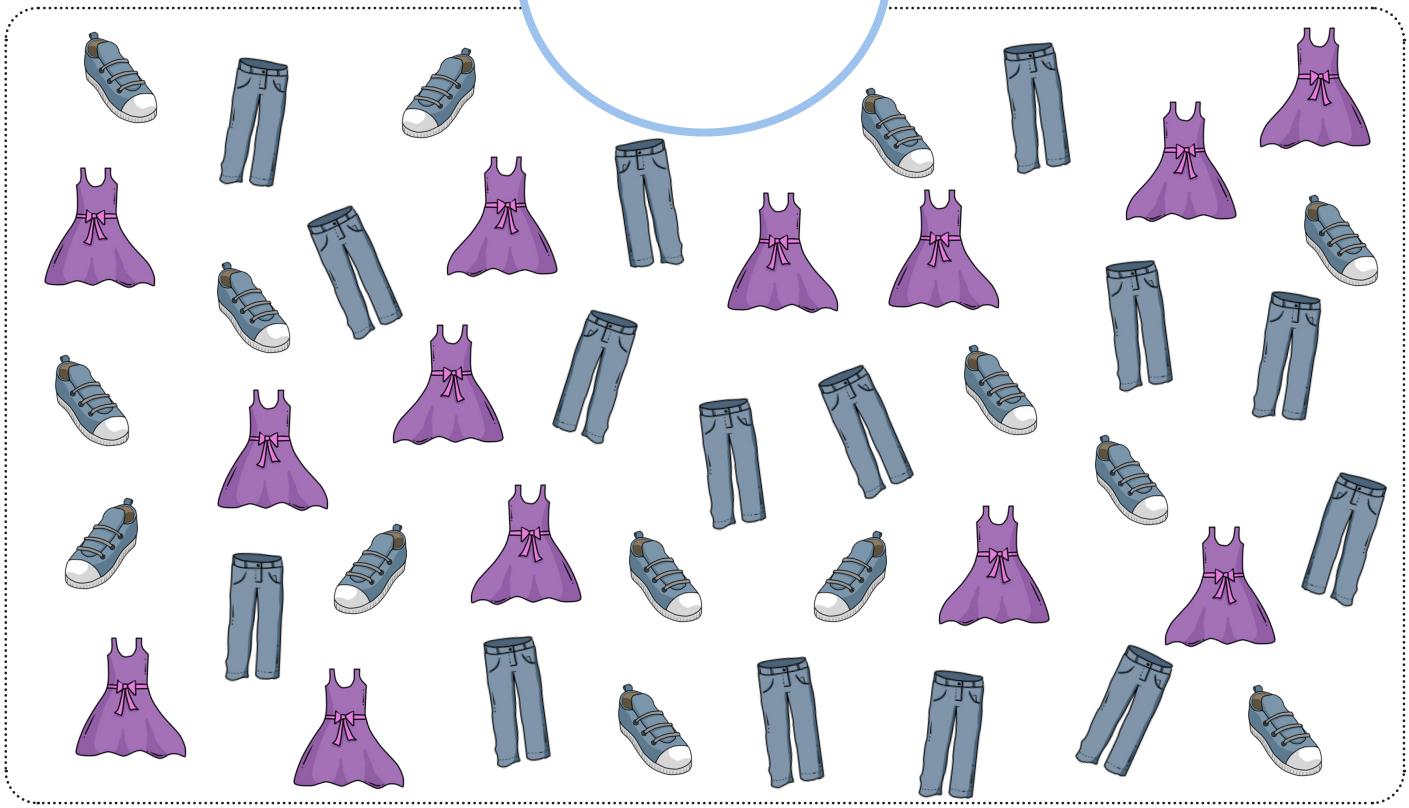

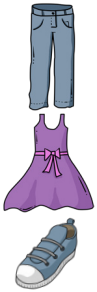

Tæl tegningerne og sæt krydser.
Hvad er der flest af?

Flest

PingoPlus
Forlaget Pingo

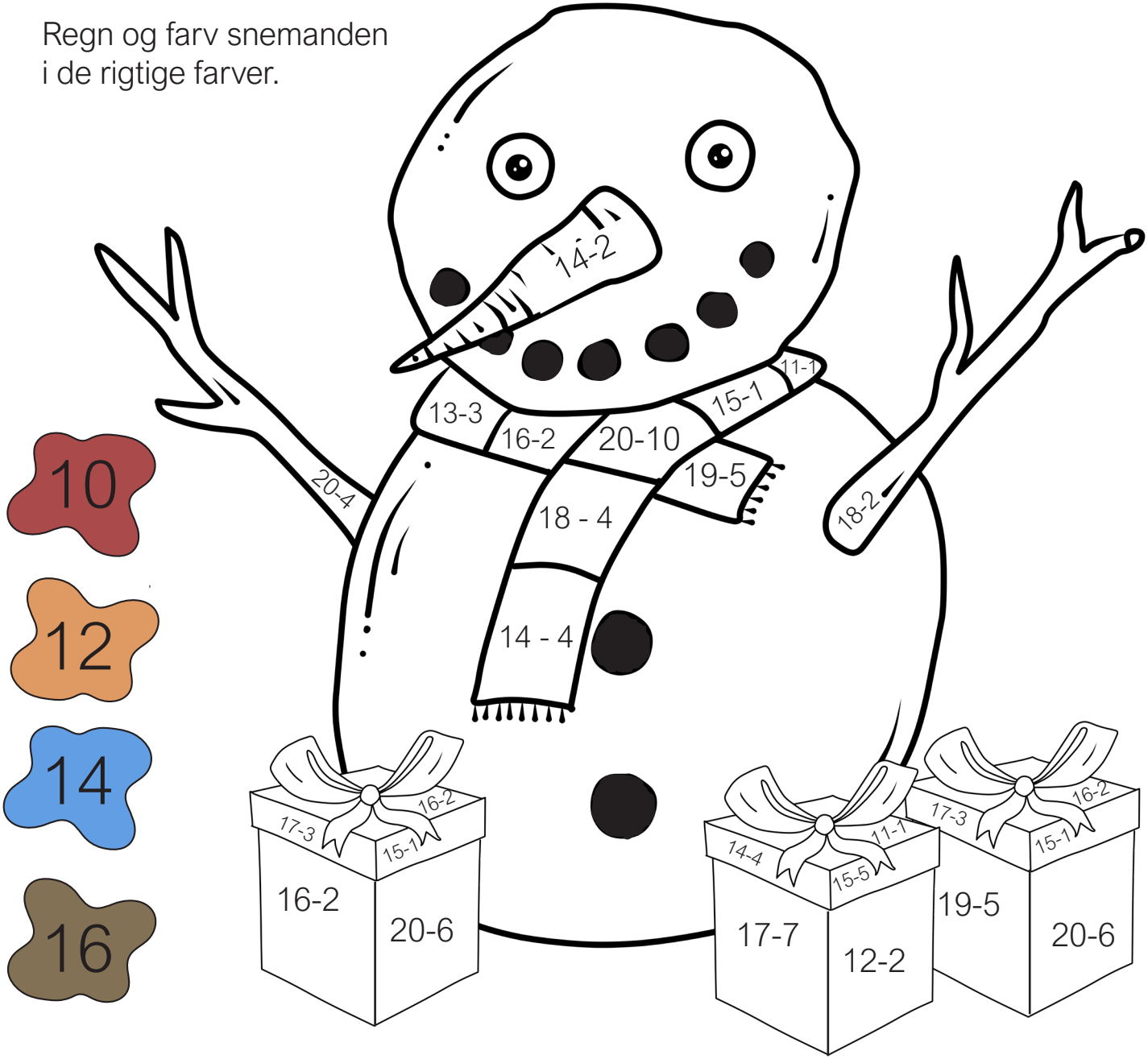

Regn og farv snemanden
i de rigtige farver.

Regn og sæt kryds.

14 - 3 = 9 ja nej

20 - 9 = 11 ja nej

16 - 3 = 13 ja nej

16 - 4 = 9 ja nej

14 - 2 = 8 ja nej

13 - 3 = 10 ja nej

10 - 5 = 5 ja nej

18 - 3 = 12 ja nej

20 - 3 = 17 ja nej

19 - 3 = 16 ja nej

17 - 6 = 11 ja nej

15 - 4 = 4 ja nej

20 - 5 = 13 ja nej

17 - 6 = 3 ja nej

PingoPlus
Forlaget Pingo

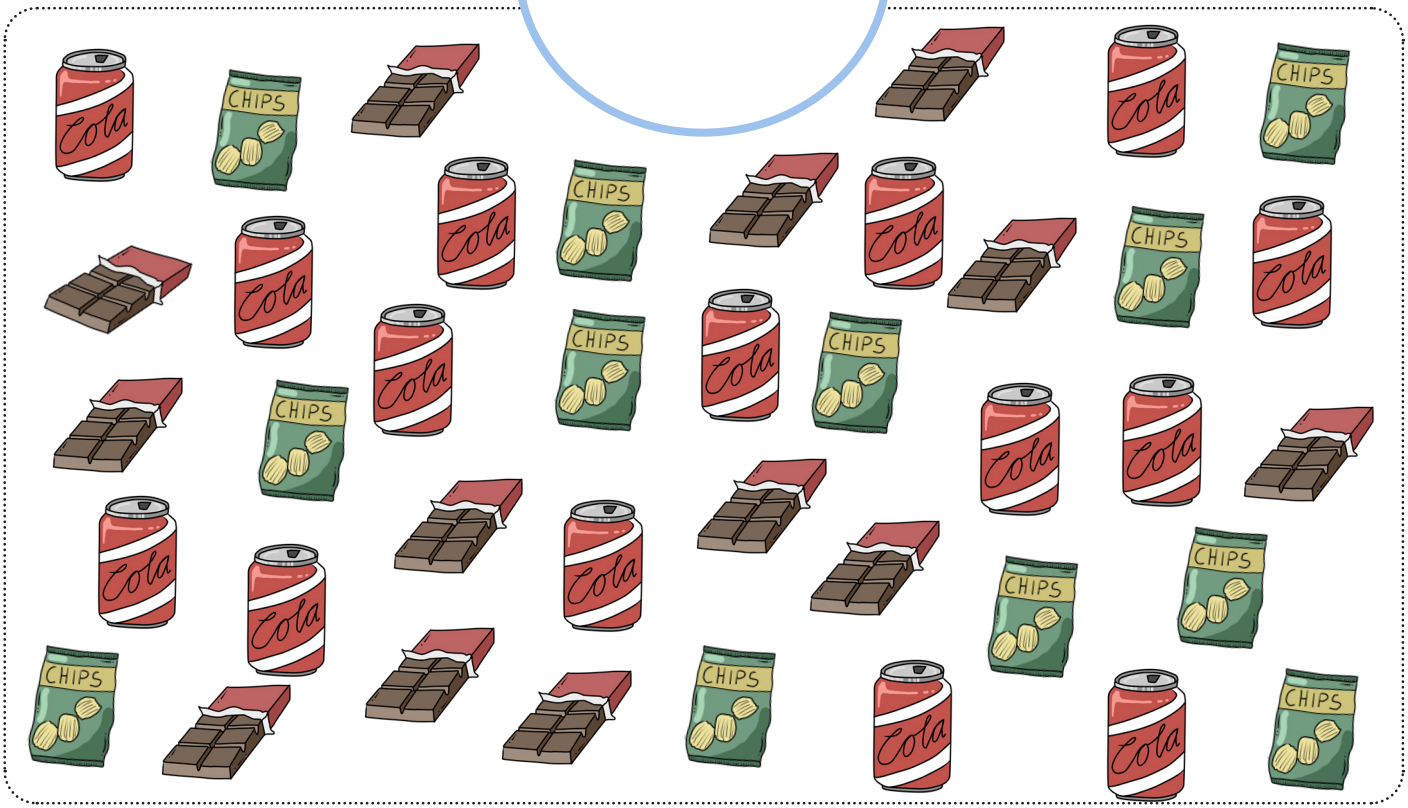

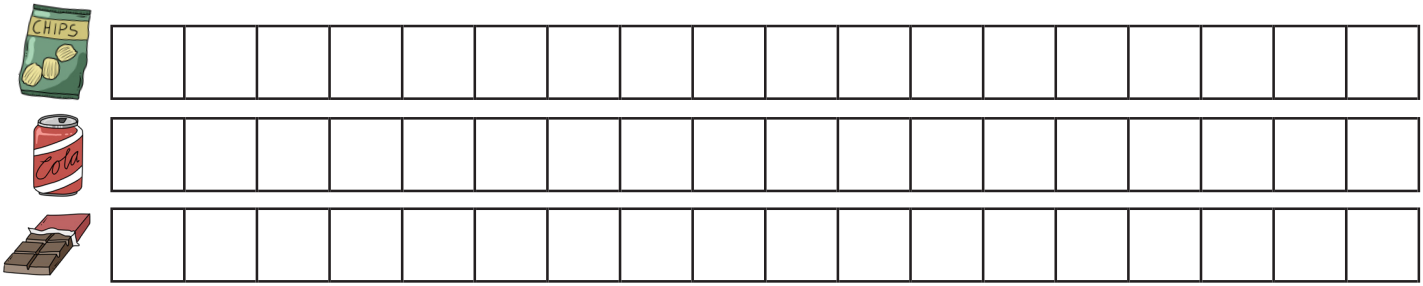

Tæl tegningerne og
sæt krydser.
Hvad er der færrest af?

Færrest

Lav regnestykket færdigt.

10 + = 15

5 + = 17

8 + = 13

9 + = 16

6 + = 10

11 + = 18

18 + = 20

15 + = 18

12 + = 14

13 + = 20

17 + = 19

14 + = 17

PingoPlus
Forlaget Pingo

Regn og sæt streg.

15 - 2	14	19 - 5
18 - 4	13	12 - 1
17 - 7	11	14 - 5
16 - 5	8	16 - 3
12 - 3	12	15 - 5
13 - 5	9	10 - 2
16 - 4	10	20 - 8

Plus perler og tal.

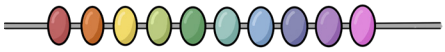 + 8 =

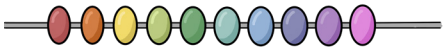 + 10 =

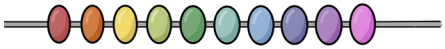 + 7 =

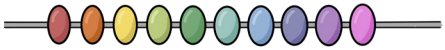 + 5 =

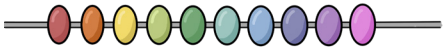 + 9 =

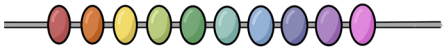 + 4 =

PingoPlus
Forlaget Pingo

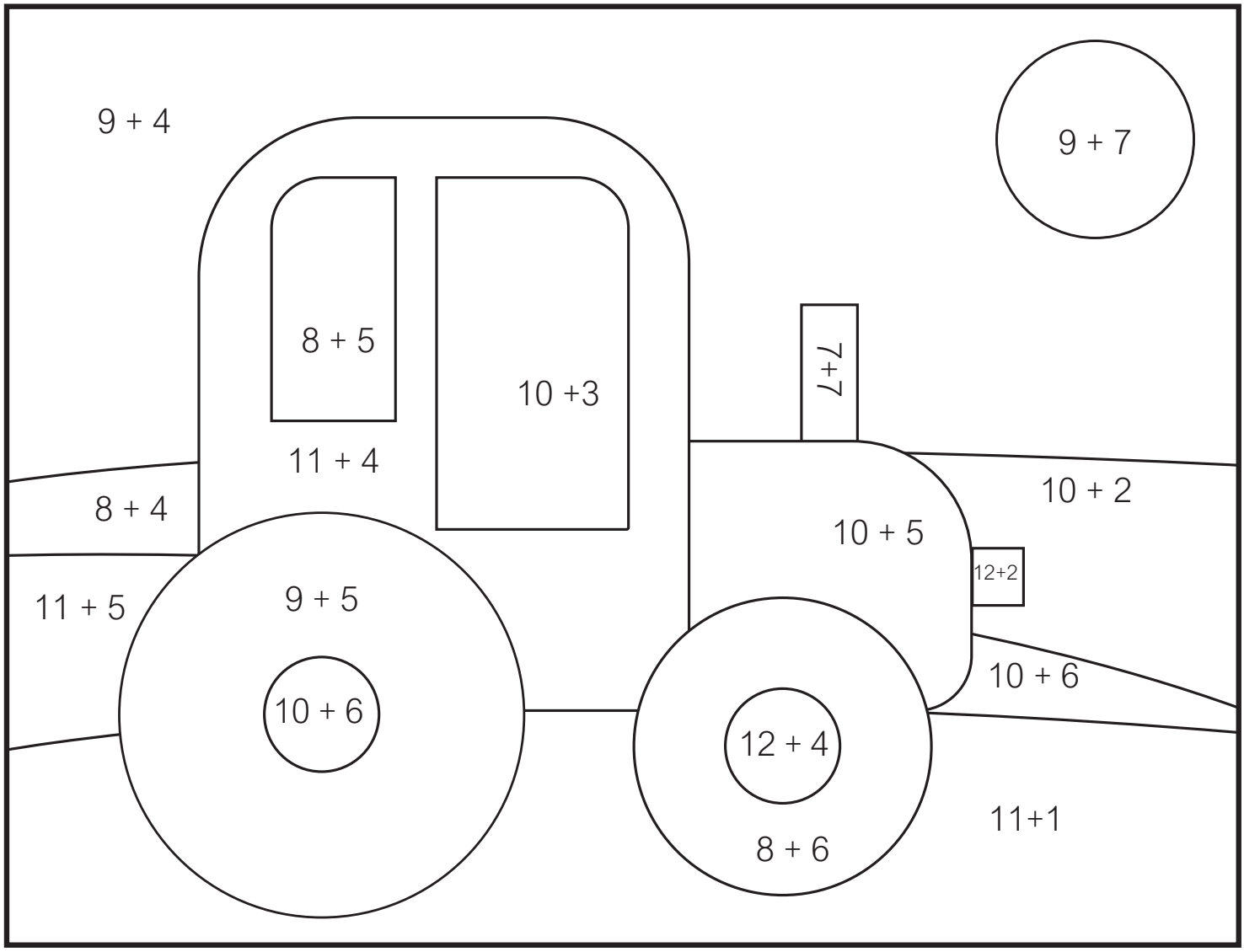

Regn og farv billedet i de rigtige farver.

12 13 14 15 16

Lav regnestykket færdigt.

10 - = 3

5 - = 1

8 - = 2

9 - = 3

6 - = 2

14 - = 10

18 - = 11

15 - = 10

18 - = 10

13 - = 12

17 - = 12

7 - = 3

PingoPlus
Forlaget Pingo

Minus perler og tal.

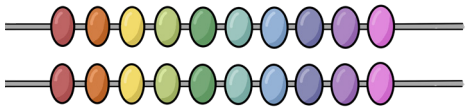

- 8 =

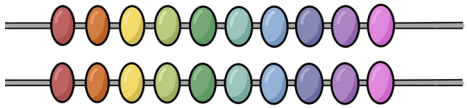

- 5 =

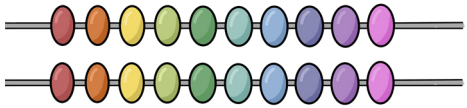

- 7 =

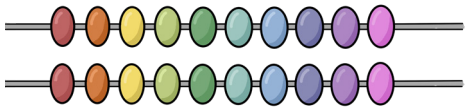

- 3 =

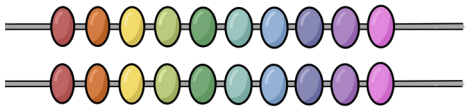

- 6 =

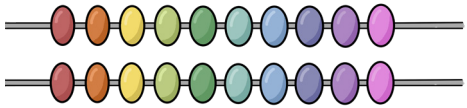

- 2 =

Hvad koster det?

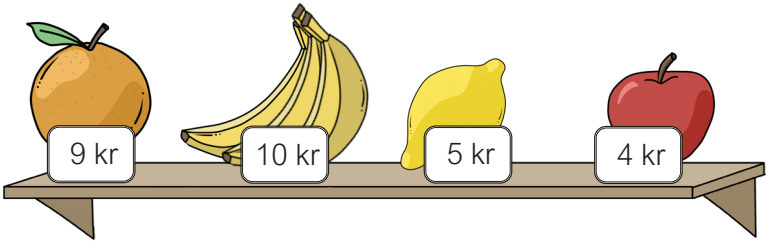

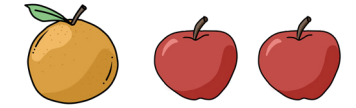

+ + =

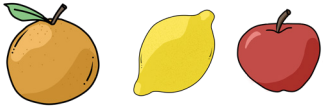

+ + =

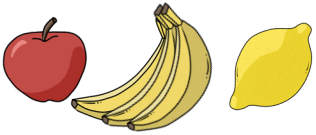

+ + =

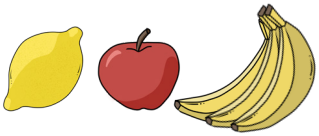

+ + =

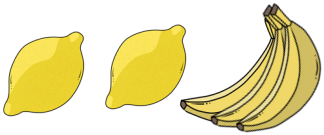

+ + =

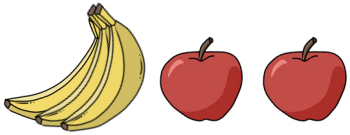

+ + =

PingoPlus
Forlaget Pingo

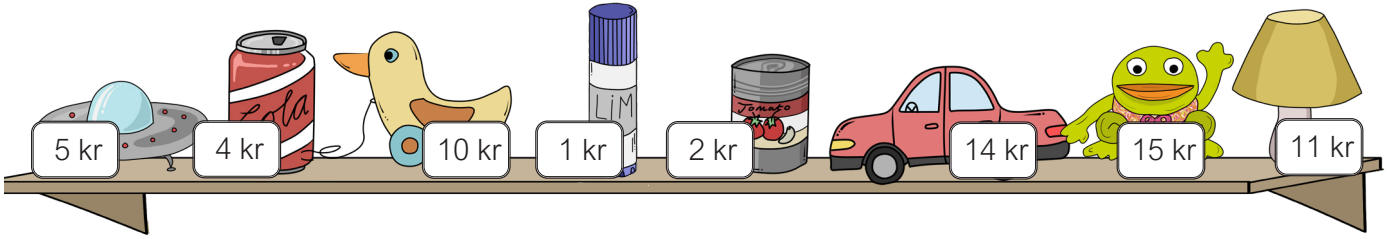
5 kr
4 kr
10 kr
1 kr
2 kr
14 kr
15 kr
11 kr

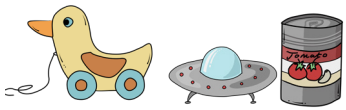

+ + =

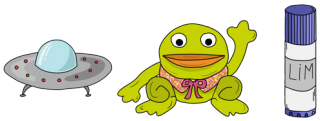

+ + =

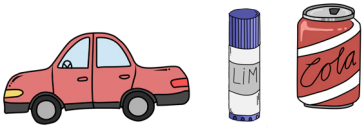

+ + =

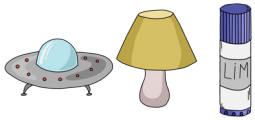

+ + =

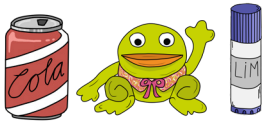

+ + =

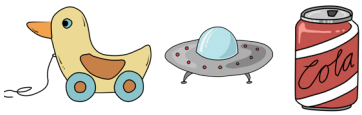

+ + =

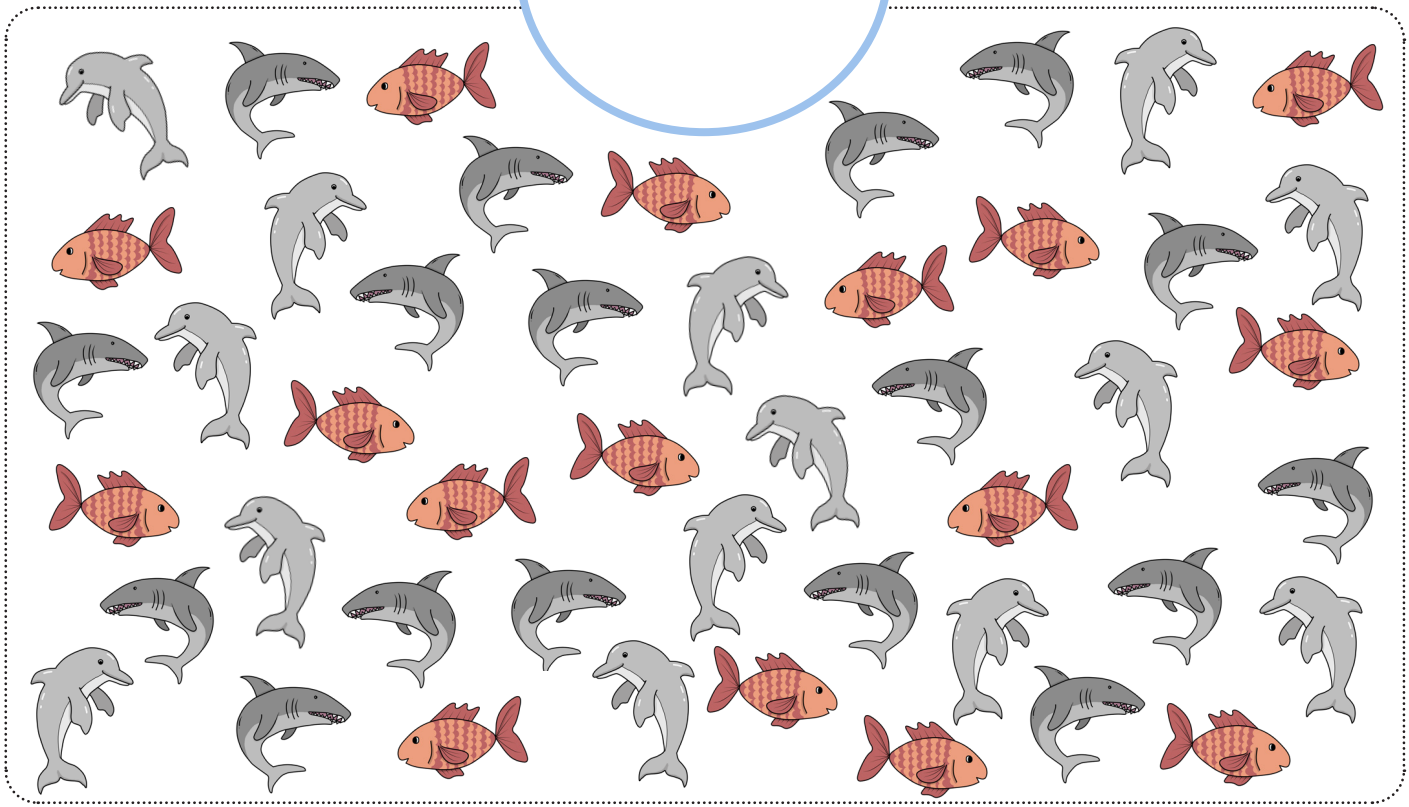

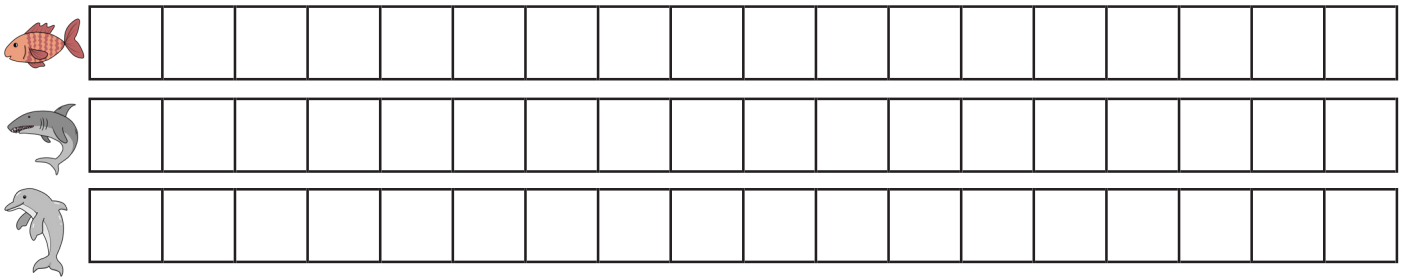

Tæl tegningerne og sæt krydser.
Hvad er der flest af?

Flest

PingoPlus
Forlaget Pingo

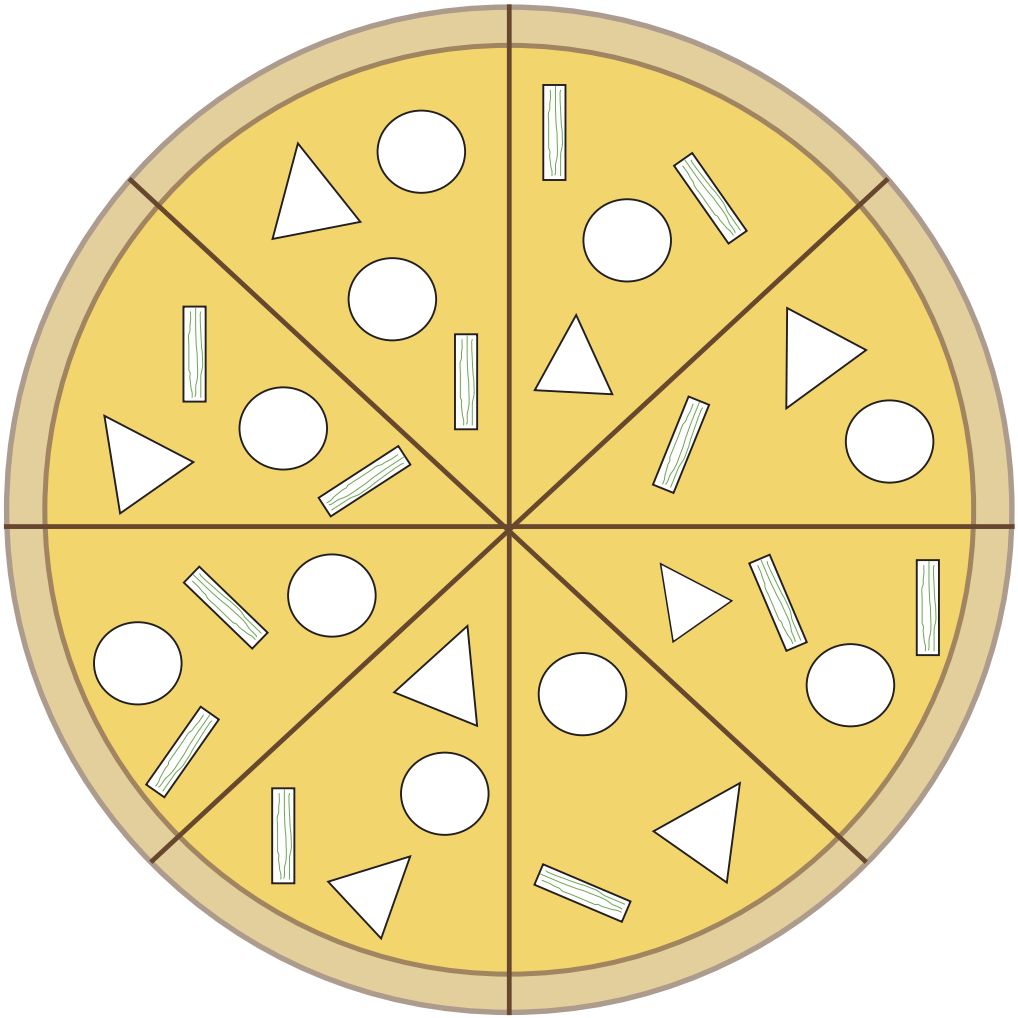

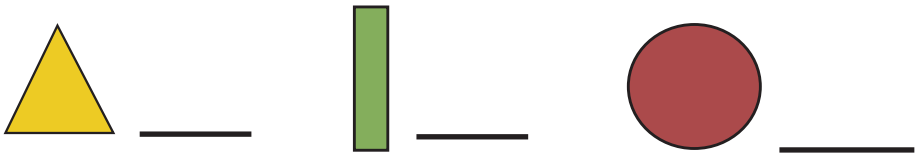

Tæl formerne og farv pizzaen.

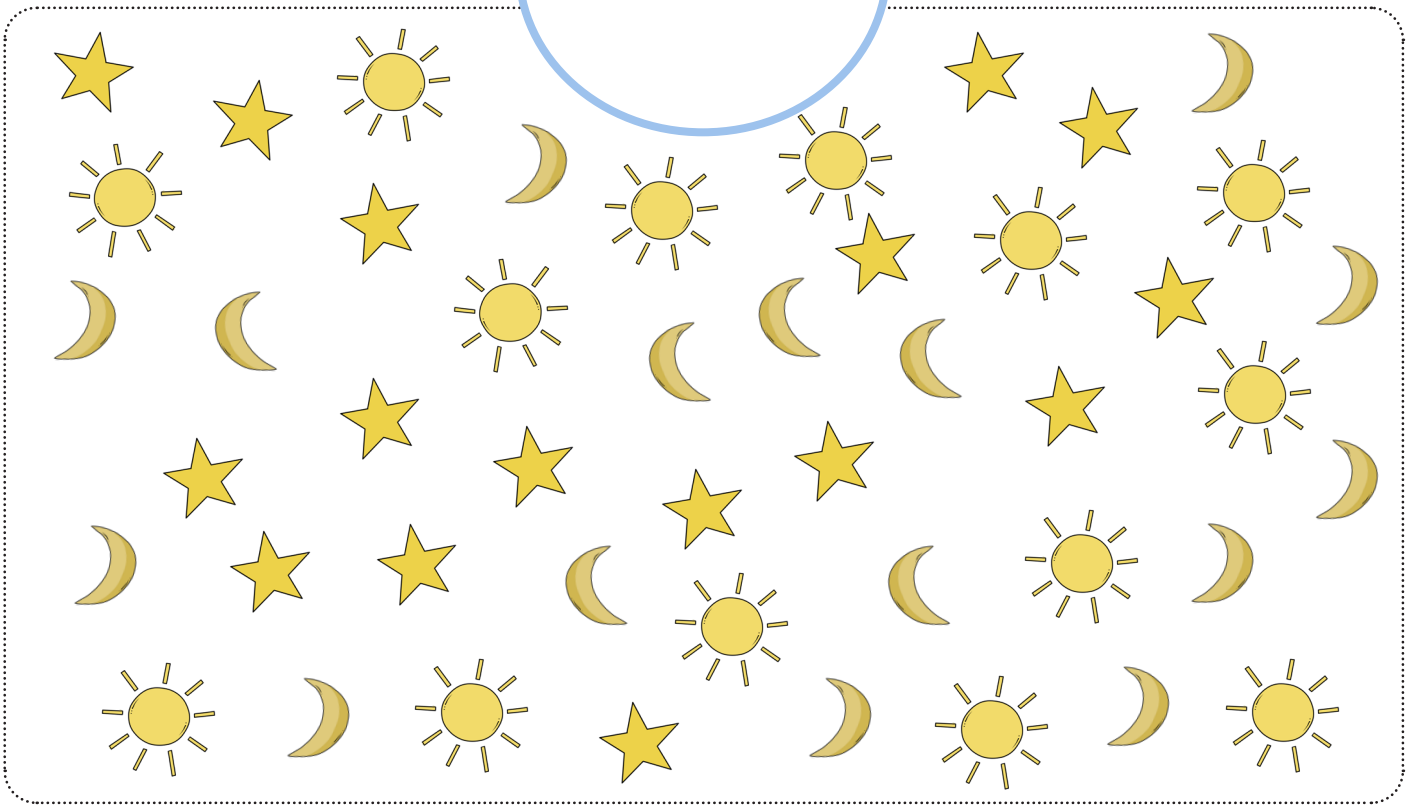

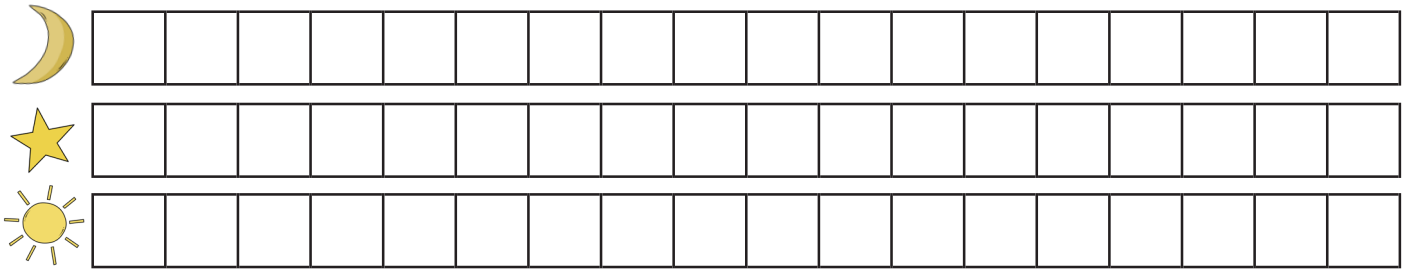

Tæl tegningerne og sæt krydser. Hvad er der færrest af?

Færrest

PingoPlus
Forlaget Pingo

Fortsæt mønsteret.

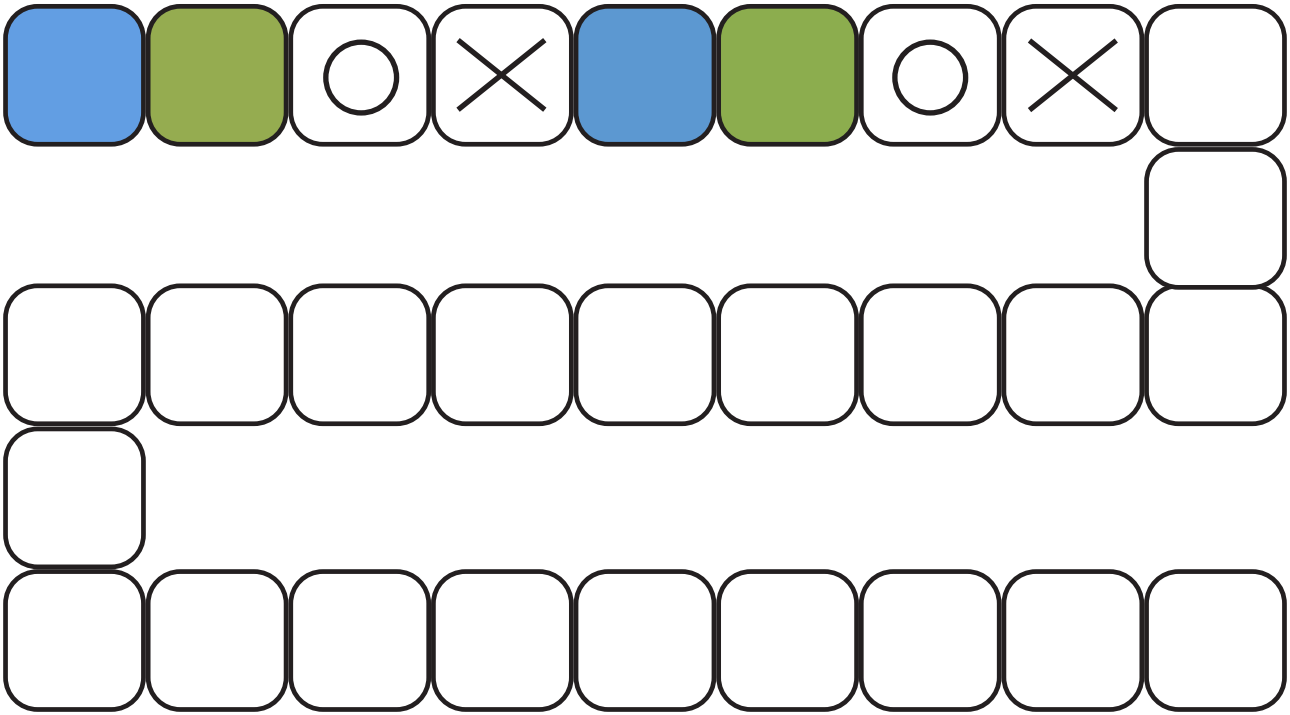

Fortsæt mønstret.

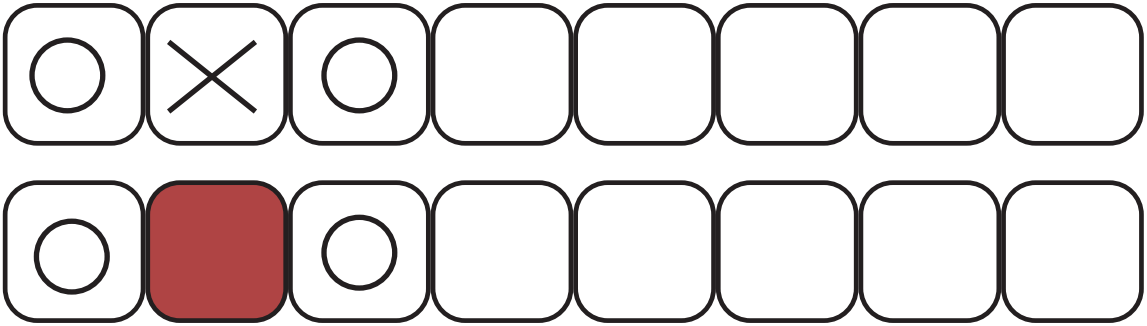

Fortsæt mønstrene.

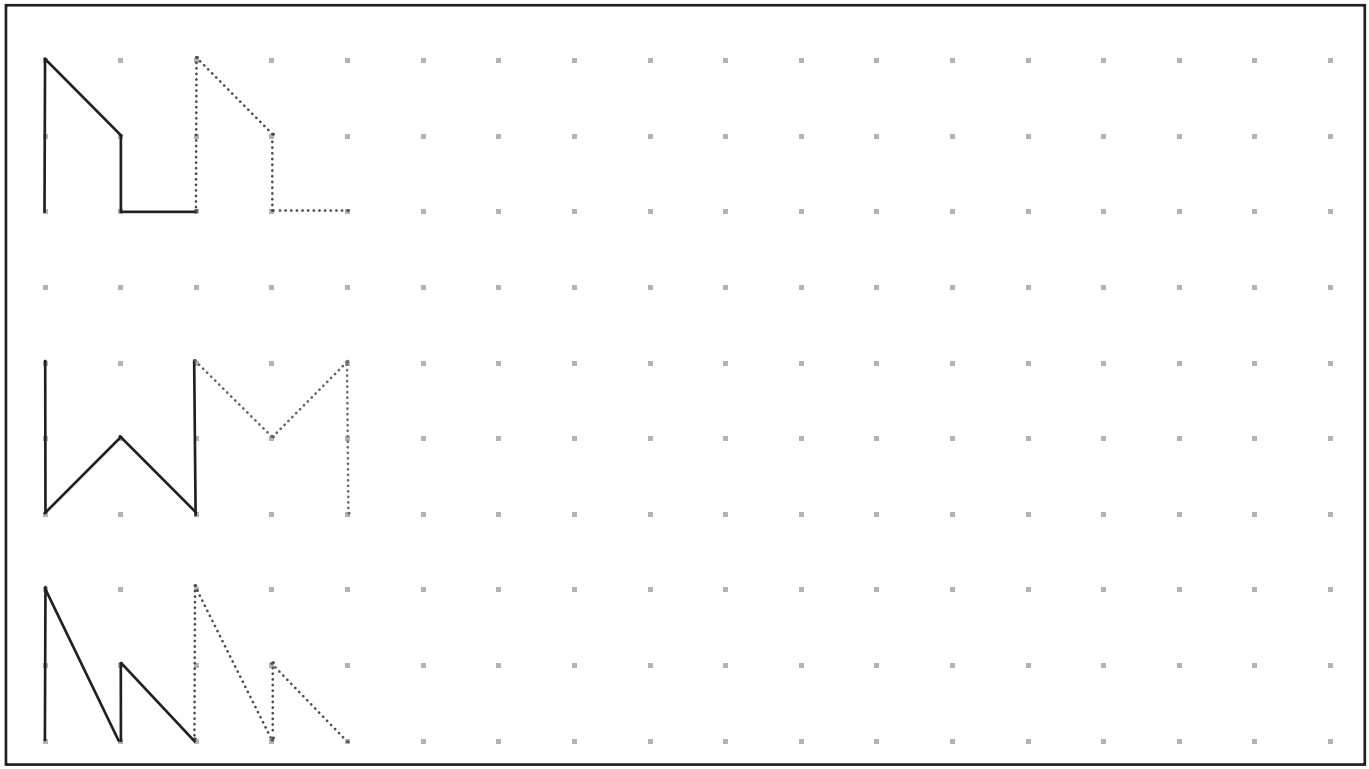

Lav dine egne mønstre.

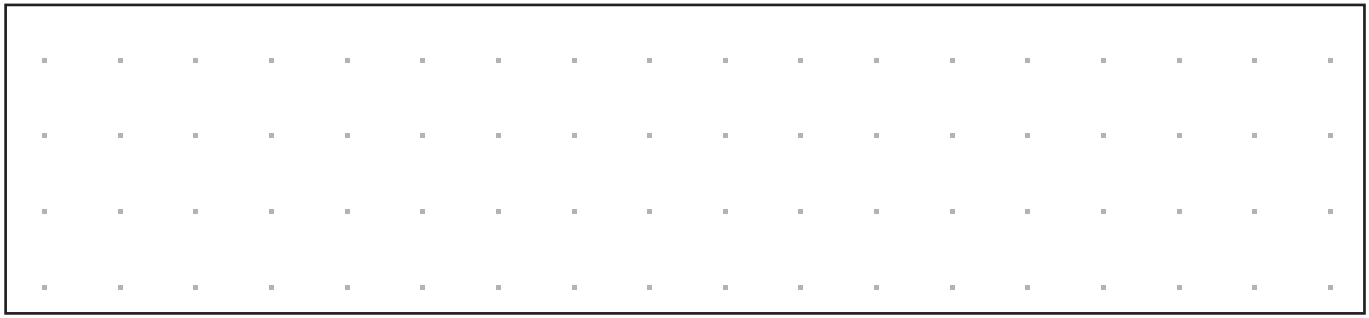

PingoPlus
Forlaget Pingo

Fortsæt mønsteret.

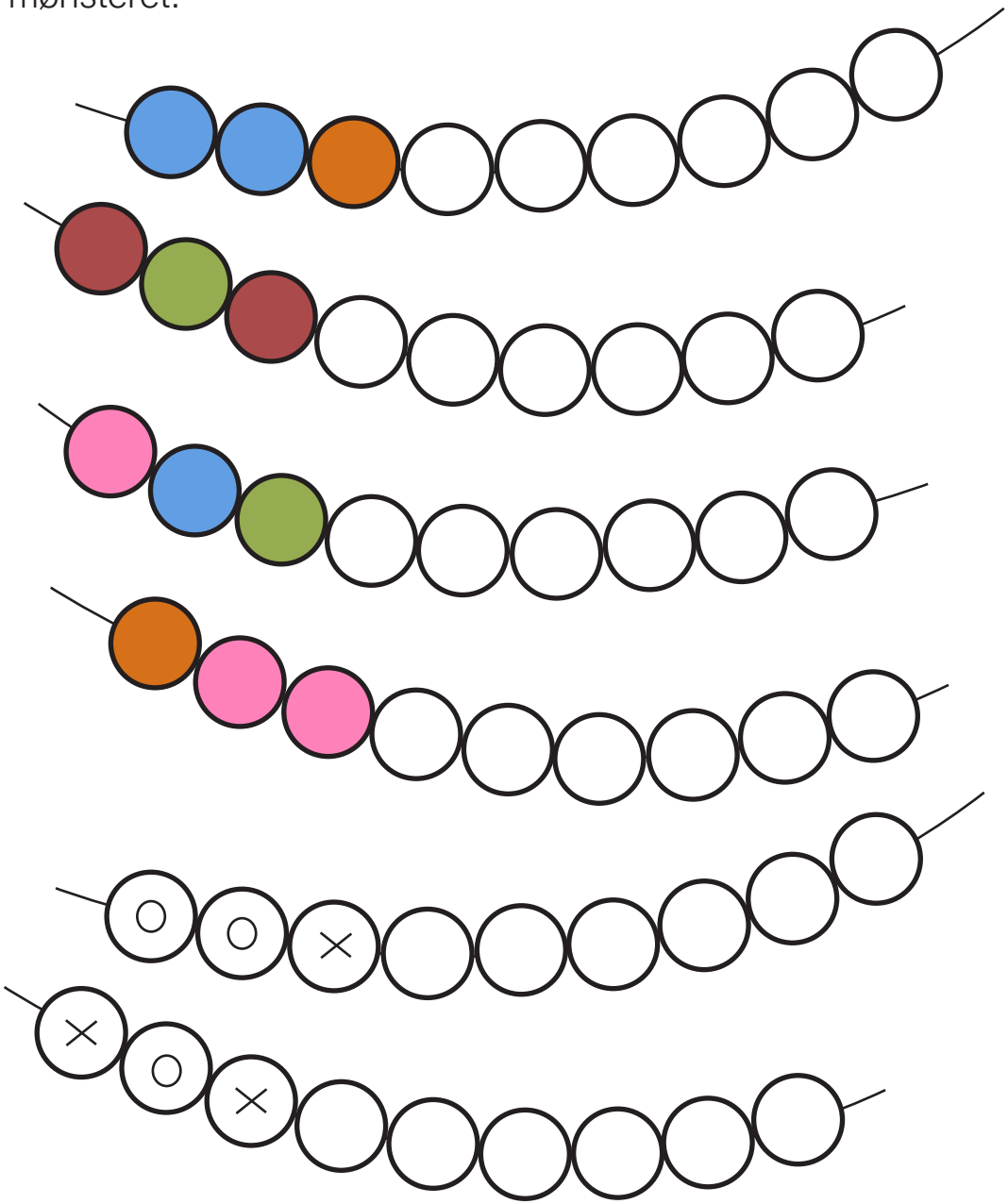

Mål og sæt streg.

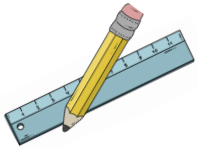

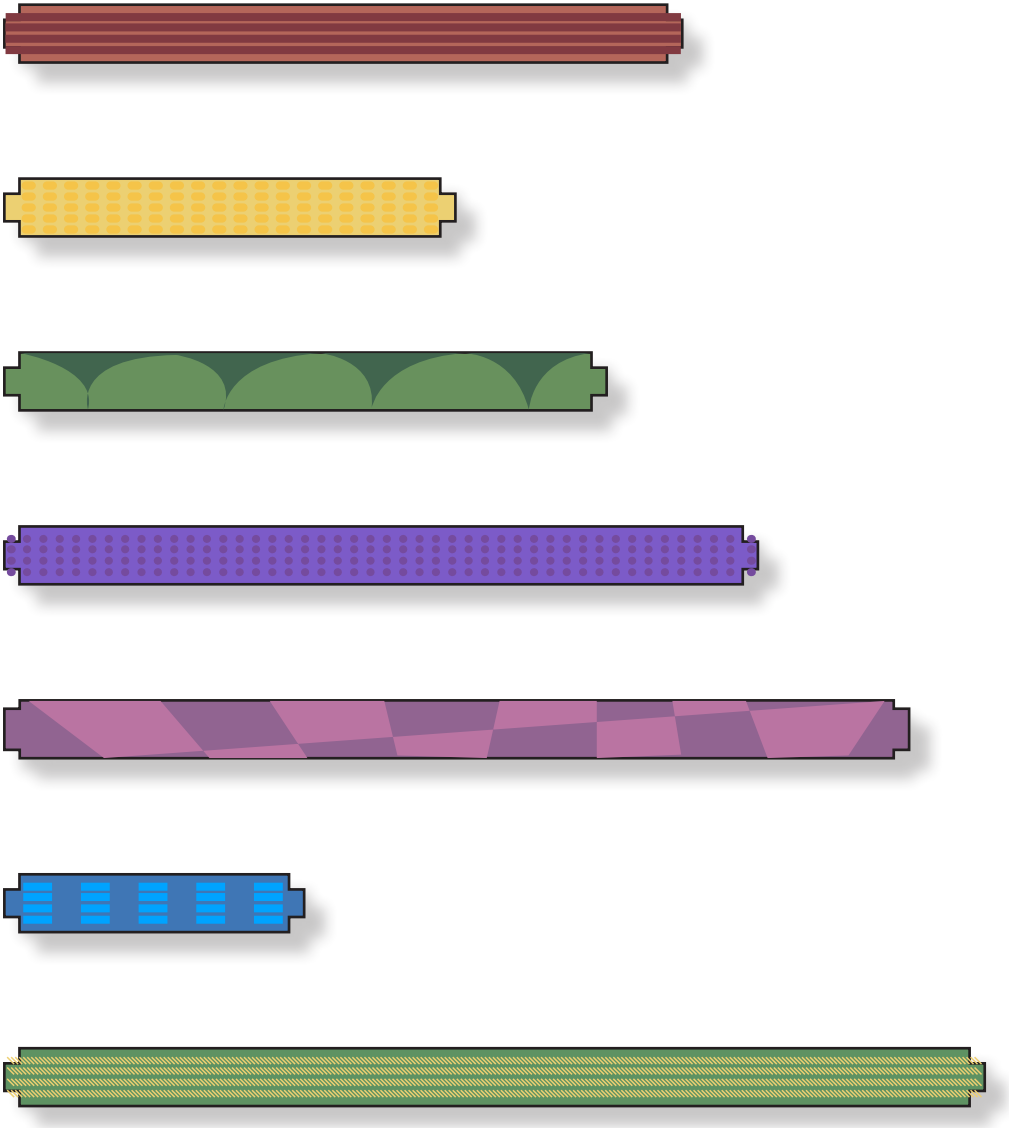

6 cm

13 cm

4 cm

8 cm

9 cm

12 cm

10 cm

PingoPlus
Forlaget Pingo

Mål og skriv.

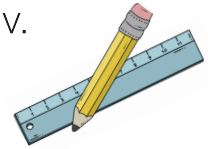

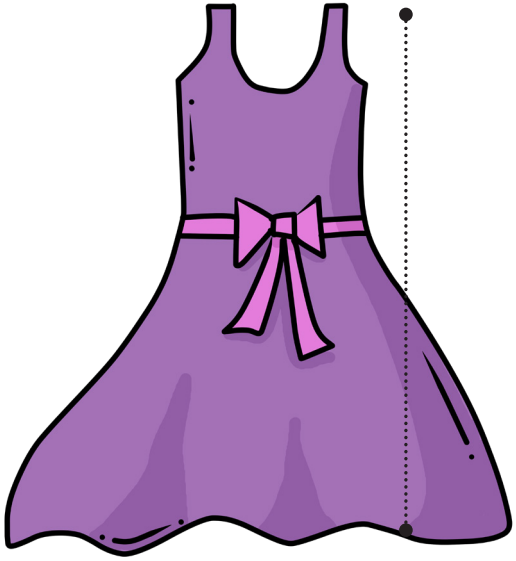

cm

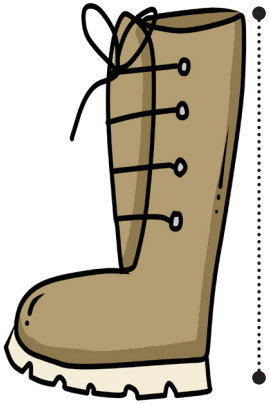

cm

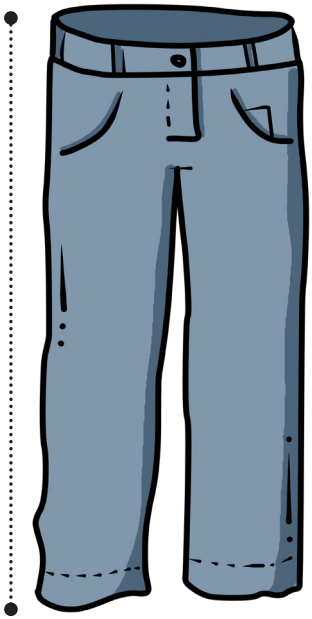

cm

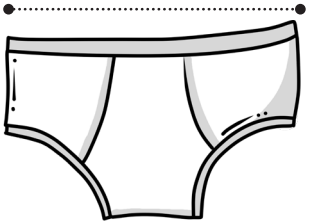

cm

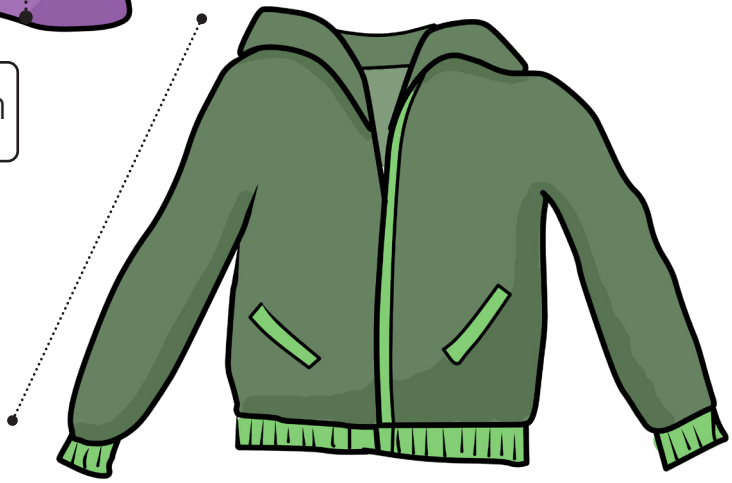

cm

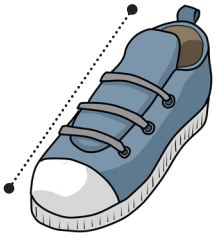

cm

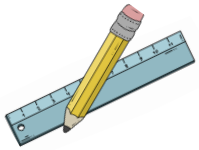

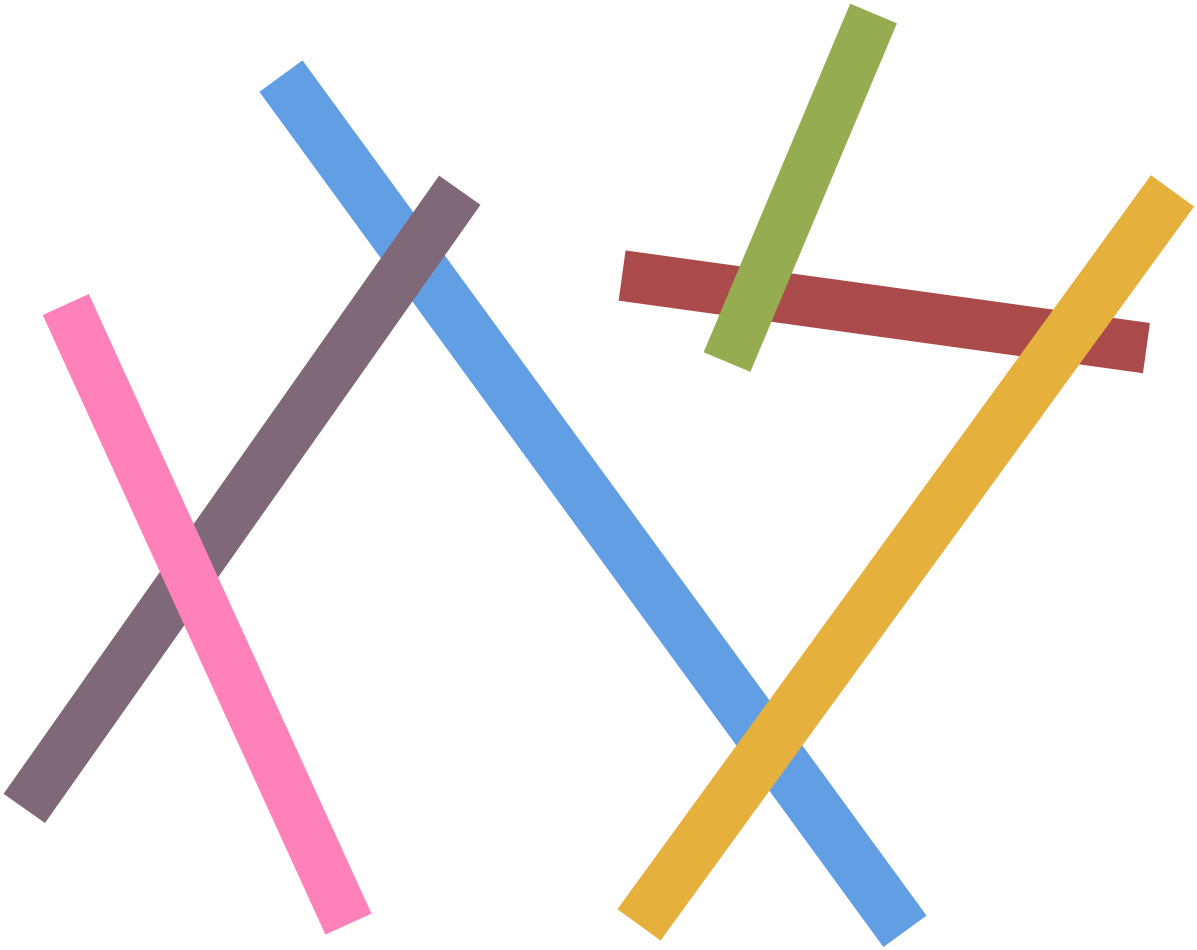

Mål og skriv.

cm	cm	cm	cm	cm	cm

PingoPlus
Forlaget Pingo

Prøv også:

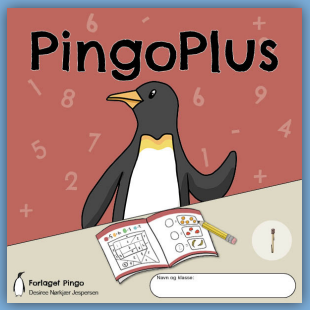

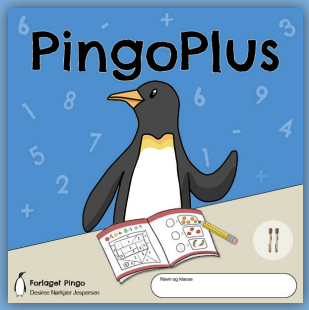

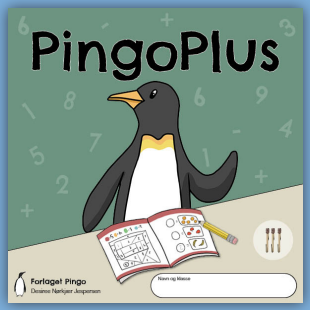

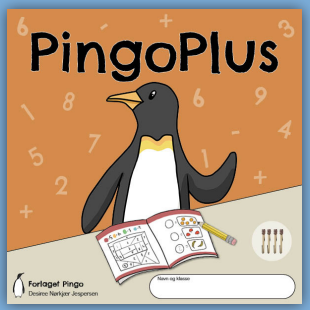

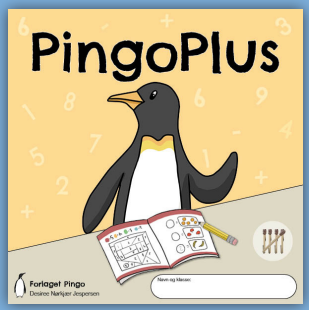

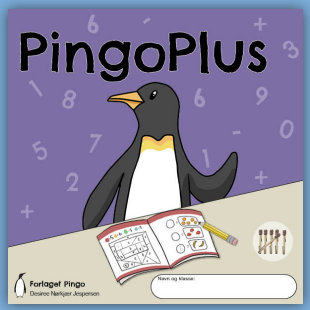

5 745000 681075